Capacity | Customary Units

Write the capacity of each individual container.

1) 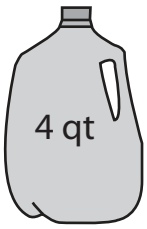

= 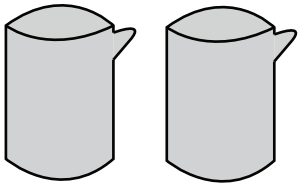

Capacity of each 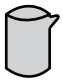 = _____qt

2)

Preview

Become a member to unlock unrestricted access to both printable and online worksheets.

www.tutoringhour.com

3) .oz

4) 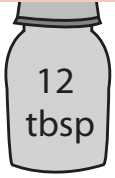

= 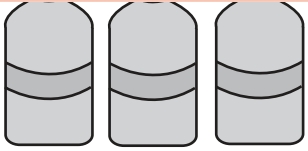

Capacity of each 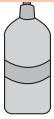 = _____tbsp

5) 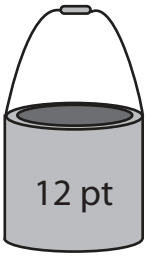

= 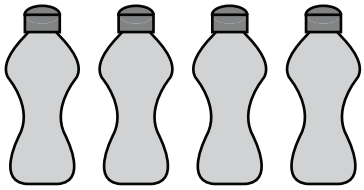

Capacity of each 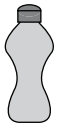 = _____pt