Radius and Diameter

Answer Key

Find the radius or diameter of each circle.

1)

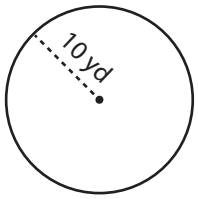

Diameter = **20 yd**

2)

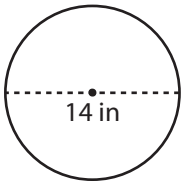

Radius = **7 in**

3)

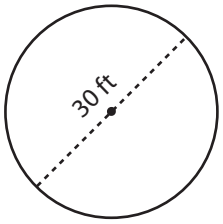

Radius = **15 ft**

4)

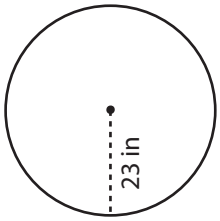

Diameter = **46 in**

5)

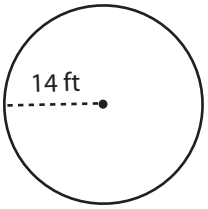

Diameter = **28 ft**

6)

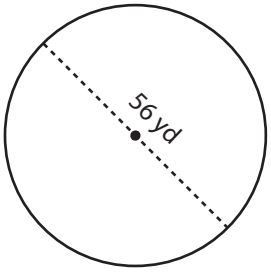

Radius = **28 yd**

7)

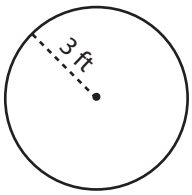

Diameter = **6 ft**

8)

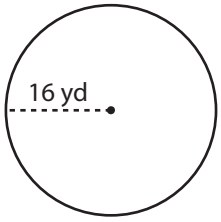

Diameter = **32 yd**

9)

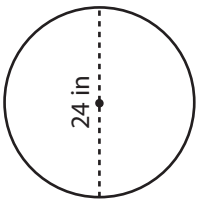

Radius = **12 in**