Count and Compare

Count the items in each set and compare them using >, <, or =.

1) 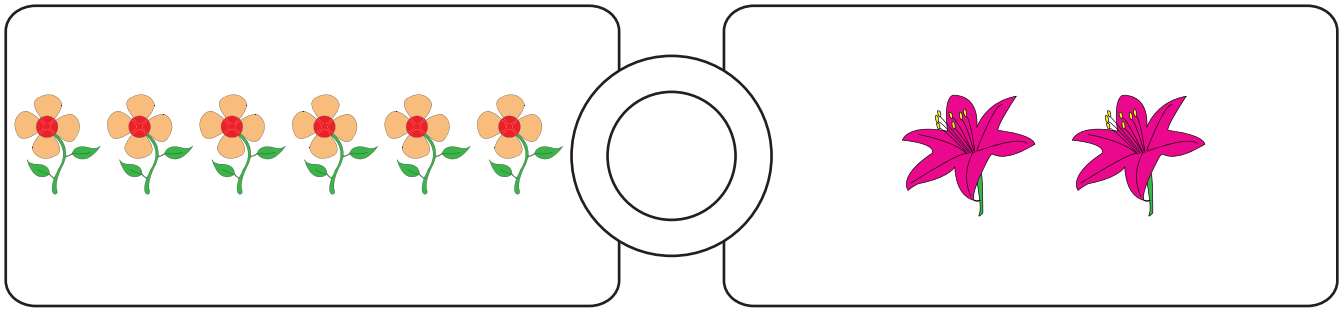

2) 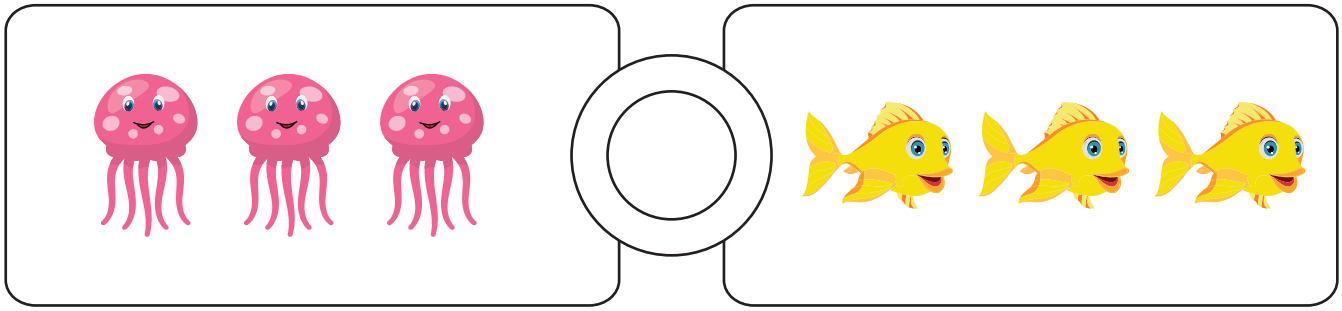

3) 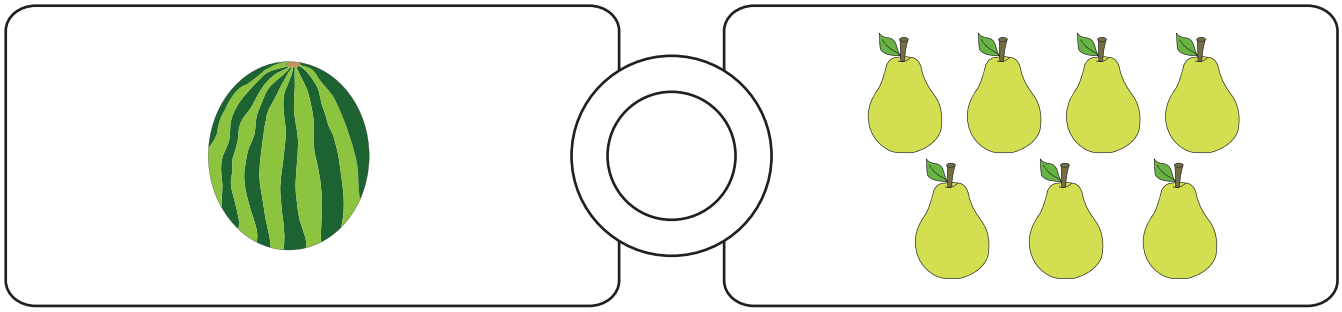

4) 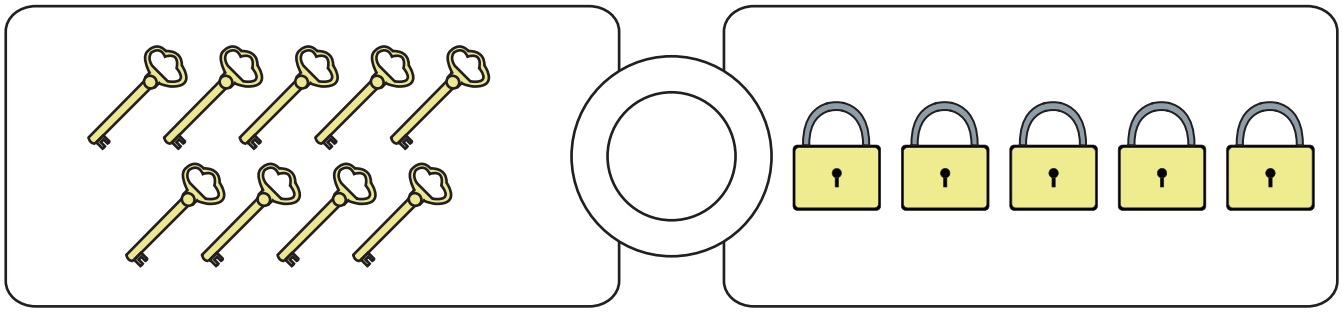

5) 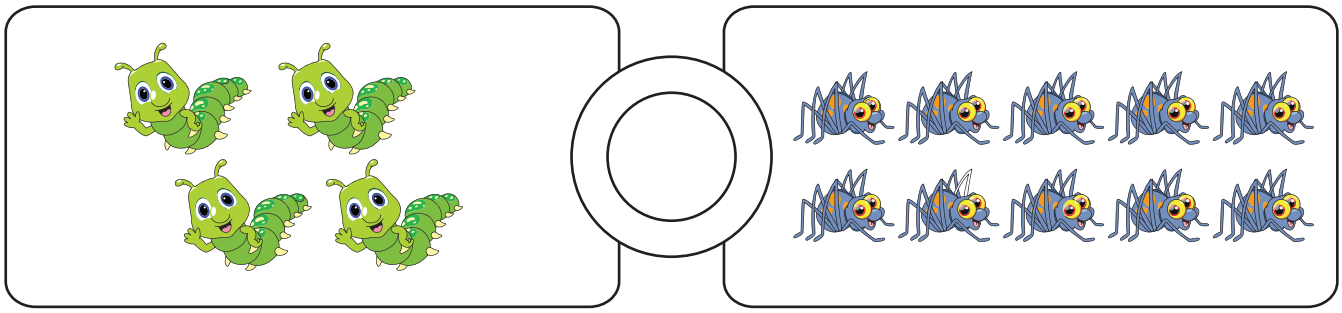