Counting Backward by Ones within 20

Count backward by ones and fill in the missing numbers.

1) 14 → ☐ → ☐ → ☐ → ☐ → ☐ → ☐

2) ☐ → ☐ → ☐ → ☐ → ☐ → ☐ → ☐

3) ☐ → ☐ → ☐ → ☐ → ☐ → ☐ → ☐

4) 18 → ☐ → ☐ → ☐ → ☐ → ☐ → ☐

5) 6 → ☐ → ☐ → ☐ → ☐ → ☐ → ☐

Preview

Become a member to unlock unrestricted access to both printable and online worksheets.

www.tutoringhour.com