


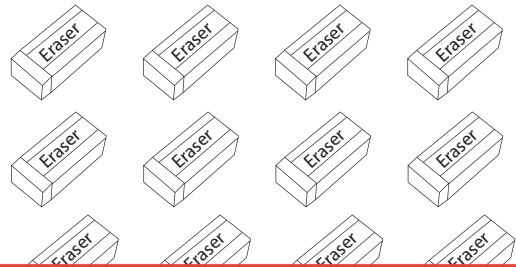
Counting to 20

Count the number of objects in each set and circle the correct number.

1)



2)



Preview

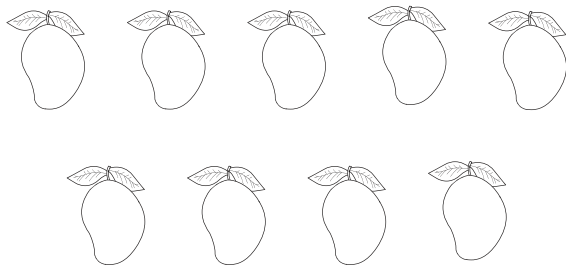
3)

Become a member to unlock
unrestricted access to both printable
and online worksheets.



www.tutoringhour.com

5)



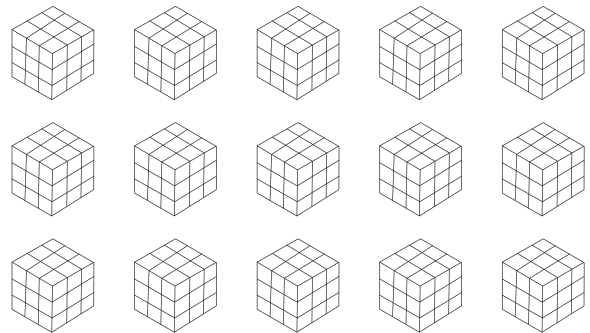
8

9

10

11

6)



15

16

17

18