Counting to 20

Count the number of objects in each set and circle the correct number.

1)

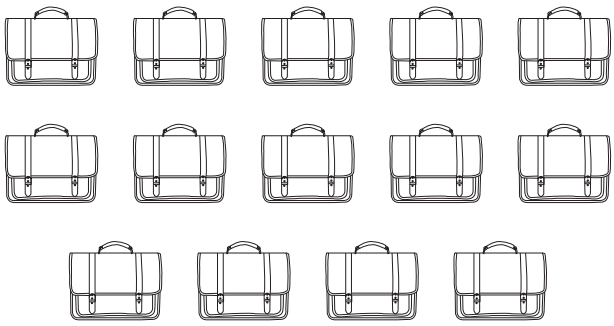

12 13 14 15

2)

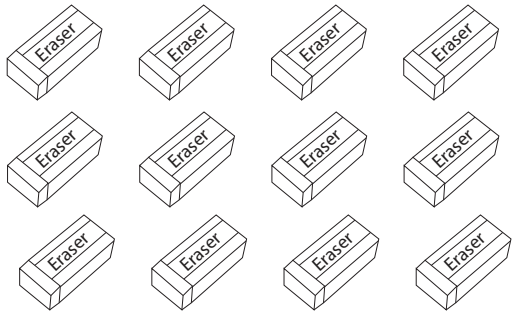

10 11 12 13

3)

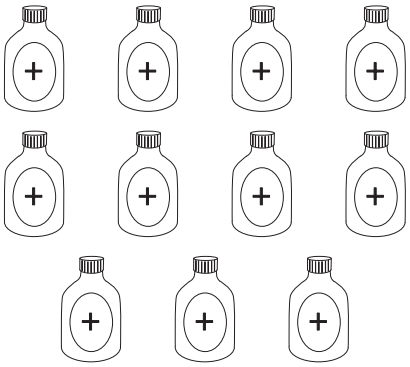

11 12 13 14

4)

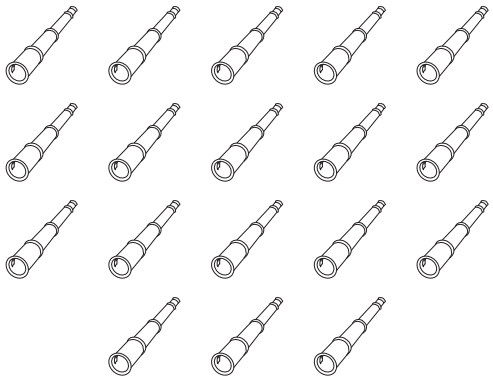

17 18 19 20

5)

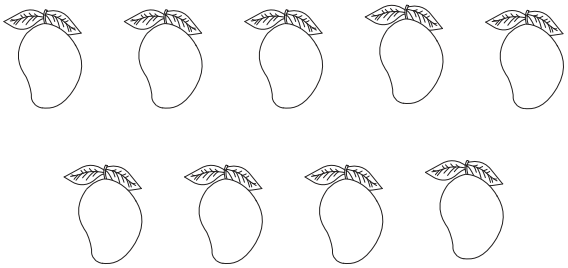

8 9 10 11

6)

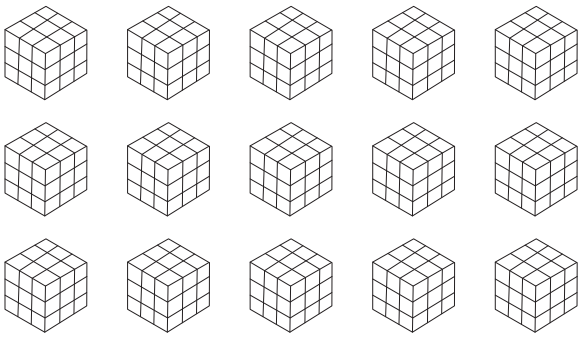

15 16 17 18