Subtracting Decimals Using Blocks | Tenths

Tens	ones	Tenths
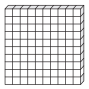	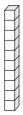	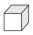

1) 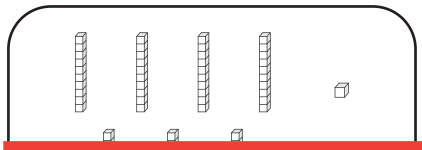 – 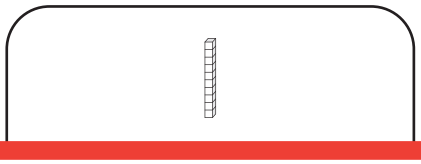 = _____

2) _____

3) _____

Preview

Become a member to unlock unrestricted access to both printable and online worksheets.

www.tutoringhour.com

4) 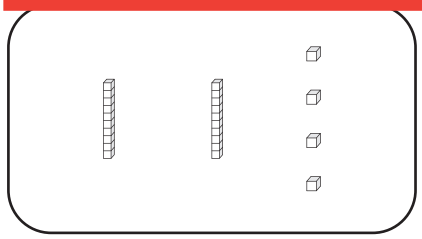 – 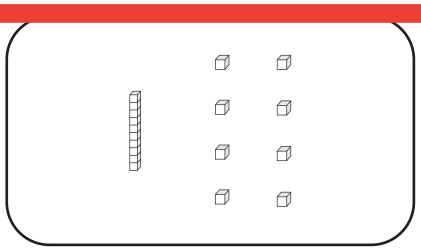 = _____

5) 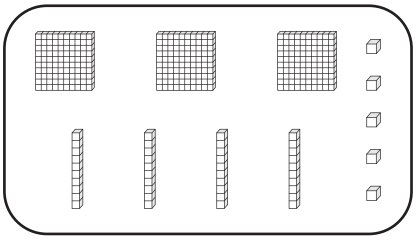 – 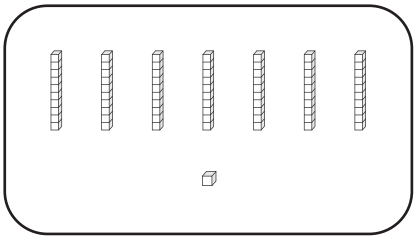 = _____