Equal Groups

Answer Key

Write a division equation to describe each model.

1)

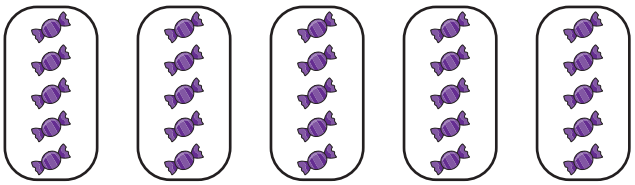

25 ÷ 5 = 5 groups

2)

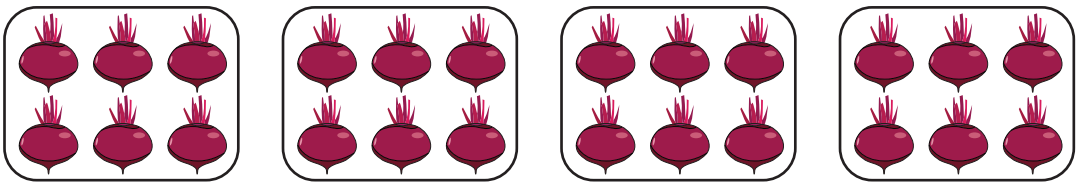

24 ÷ 6 = 4 groups

3)

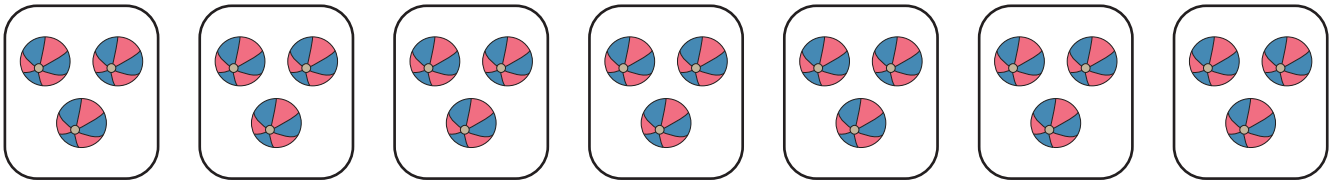

21 ÷ 3 = 7 groups

4)

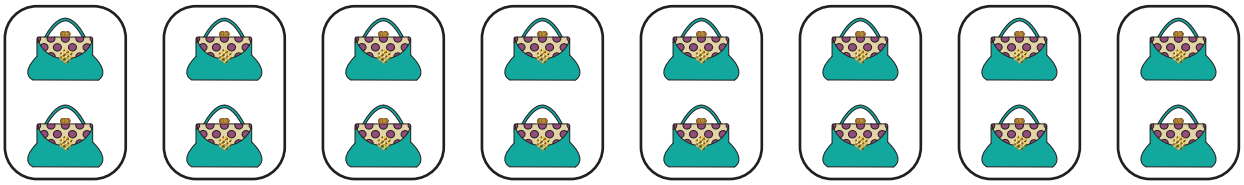

16 ÷ 2 = 8 groups

5)

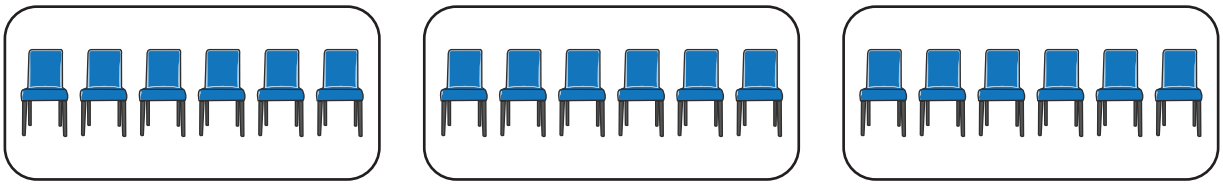

18 ÷ 6 = 3 groups