Adding Fractions Using Visual Models

A) Observe each fraction model and complete the addition equation.

1) 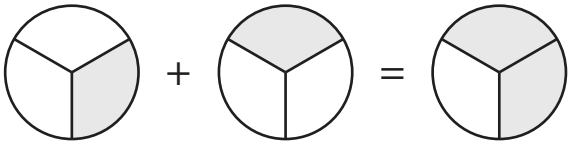

$\frac{1}{3} + \frac{1}{3} = \square$

2) 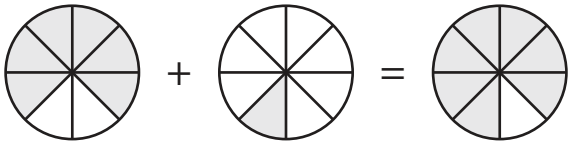

$\frac{6}{8} + \frac{1}{8} = \square$

3) 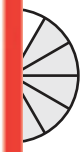

5) 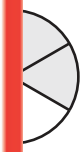

5 5 $\square$

6 6 $\square$

Preview

Become a member to unlock unrestricted access to both printable and online worksheets.

www.tutoringhour.com

B) Which of the following models represents a pair of fractions that sum up to $\frac{7}{10}$?

a) 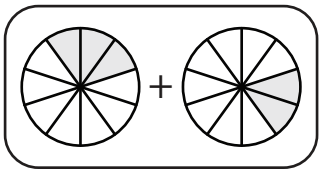

b) 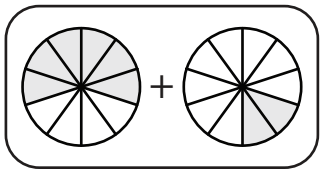

c) 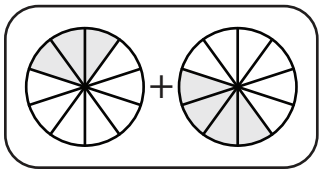