Dividing Fractions | Visual Models

Divide the unit fractions by whole numbers using the models given.

1)

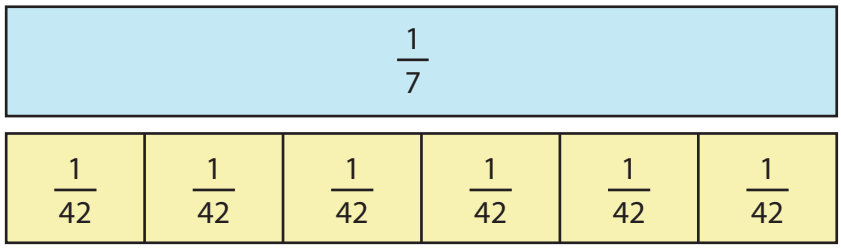

$\frac{1}{7} \div 6 =$ ☐

2)

3)

4)

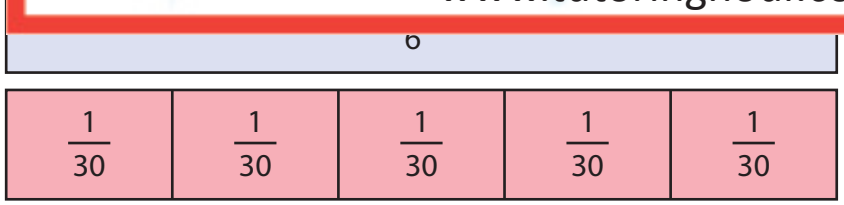

$\frac{1}{6} \div 5 =$ ☐

5)

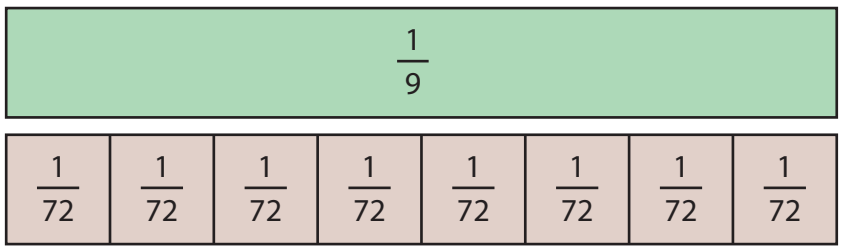

$\frac{1}{9} \div 8 =$ ☐

Preview

Become a member to unlock unrestricted access to both printable and online worksheets.

www.tutoringhour.com