Partitioning Shapes into Equal Parts

Answer Key

Divide the shapes into equal parts as directed. **(Illustrations may vary.)**

1)

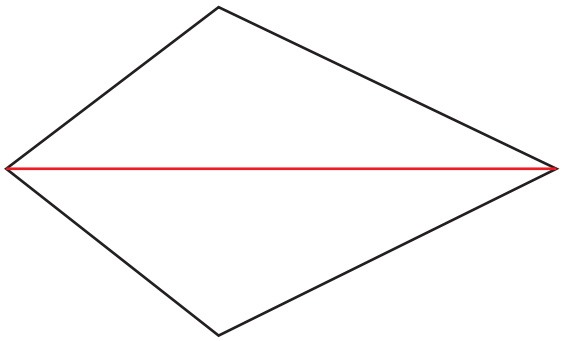

Draw a line to divide the kite into two triangles.

2)

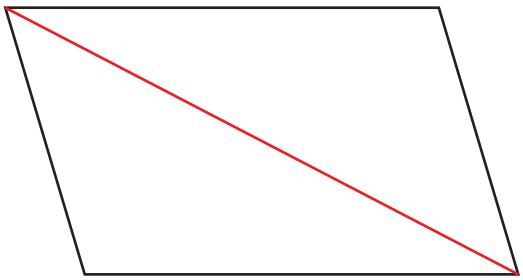

Draw a line to divide the parallelogram into two triangles.

3)

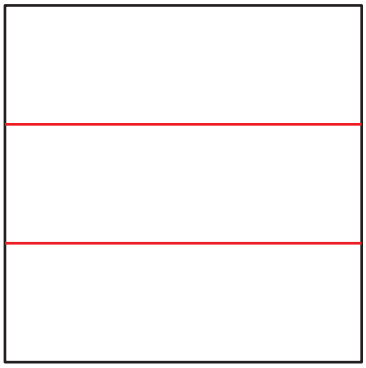

Draw lines to divide the square into three rectangles.

4)

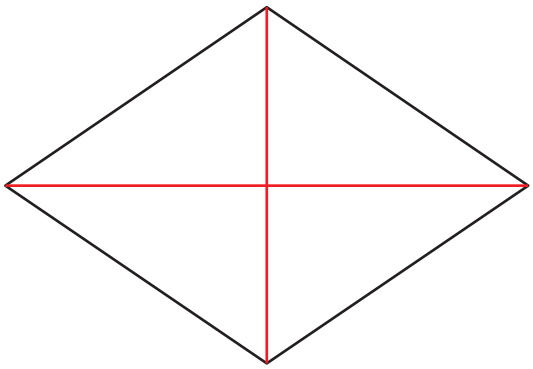

Draw lines to divide the rhombus into four triangles.

5)

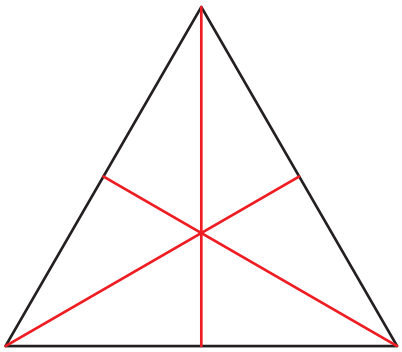

Draw lines to divide the triangle into six triangles.

6)

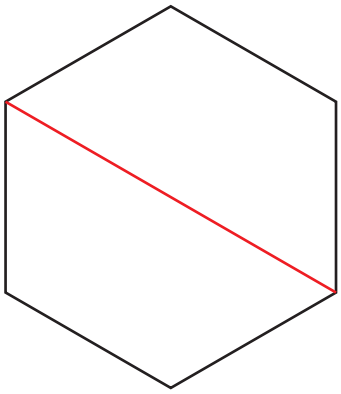

Draw a line to divide the hexagon into two trapezoids.