Partitioning Shapes into Equal Parts

Divide the shapes into equal parts as directed.

1)

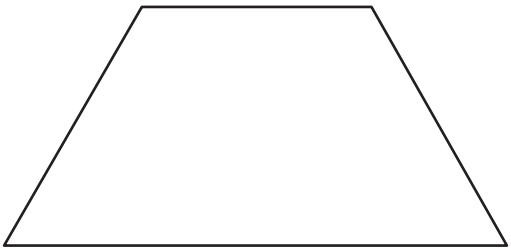

Draw a line to divide the trapezoid into two trapezoids.

2)

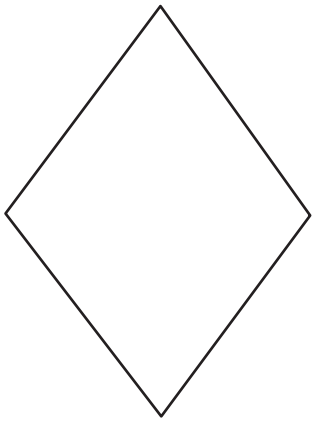

Draw a line to divide the rhombus into two triangles.

3)

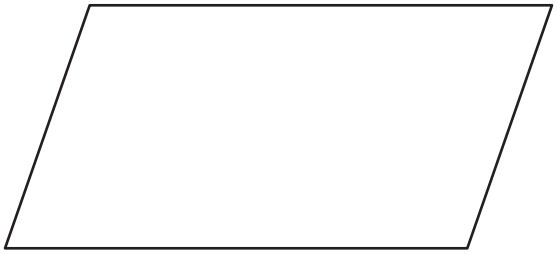

Draw lines to divide the parallelogram into three parallelograms.

4)

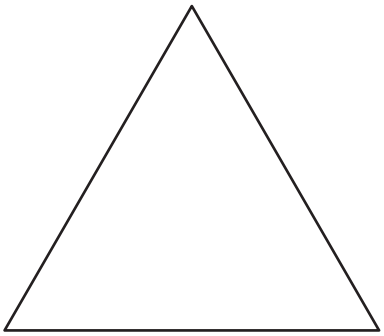

Draw lines to divide the triangle into four triangles.

5)

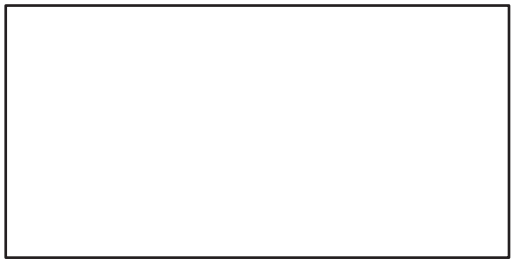

Draw lines to divide the rectangle into eight squares.

6)

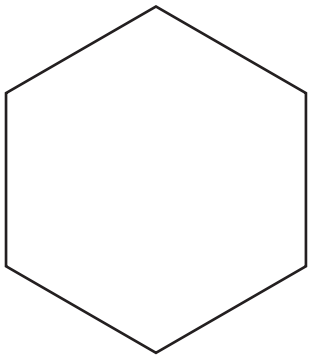

Draw lines to divide the hexagon into six kites.