Fractions of a Group

Observe each group of pictures and write the fraction to show what part of the set is colored.

1)

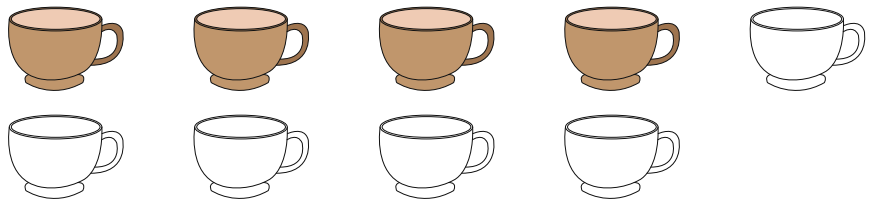

2)

3)

4)

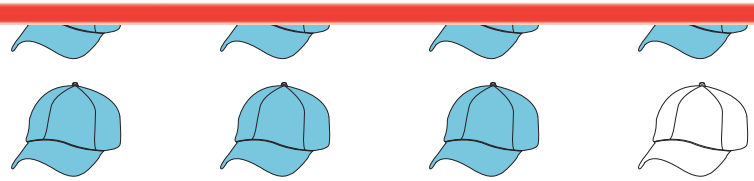

5)

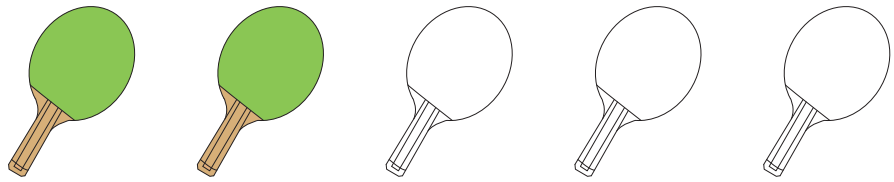

Preview

Become a member to unlock unrestricted access to both printable and online worksheets.

www.tutoringhour.com