Simplifying Fractions

Simplify each fraction using the given models.

1

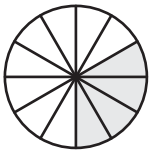

=

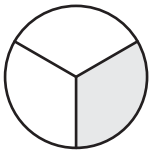

$\frac{4}{12}$ =

2

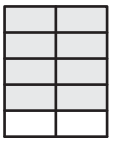

=

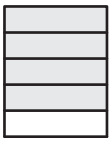

$\frac{8}{10}$ =

3

5

$\frac{2}{4}$ = _____

$\frac{10}{14}$ = _____

7

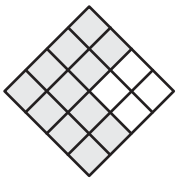

=

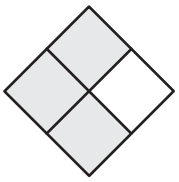

$\frac{12}{16}$ = _____

8

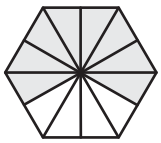

=

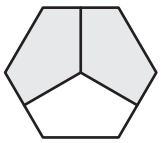

$\frac{8}{12}$ = _____

Preview

Become a member to unlock unrestricted access to both printable and online worksheets.

www.tutoringhour.com