Number Line Addition

Answer Key

Find the sum using the number line.

1)

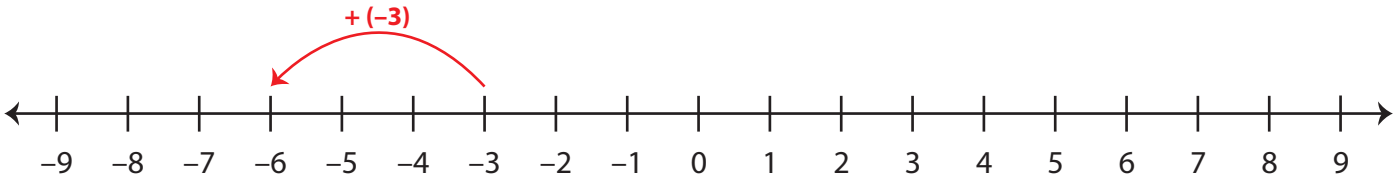

$-3 + (-3) =$ **−6**

2)

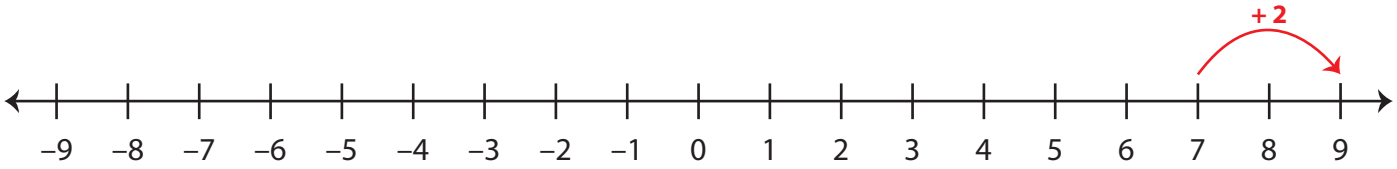

$7 + 2 =$ **9**

3)

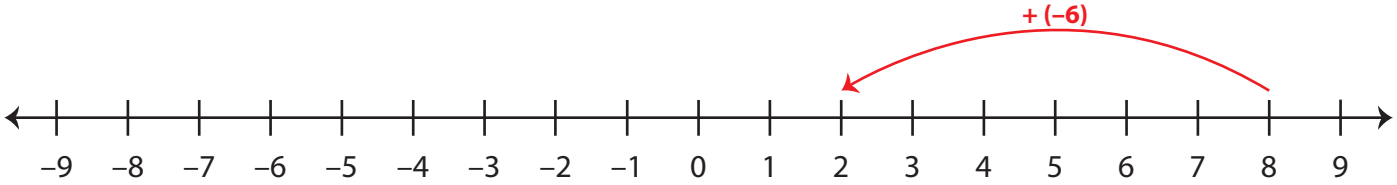

$8 + (-6) =$ **2**

4)

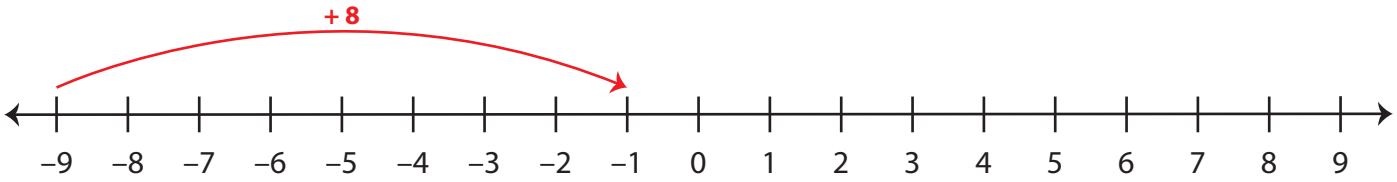

$-9 + 8 =$ **−1**

5)

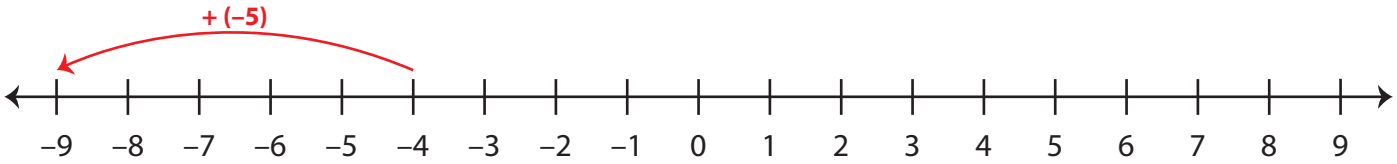

$-4 + (-5) =$ **−9**