Integers on a Number Line

A) Locate the integers on the number line.

1)

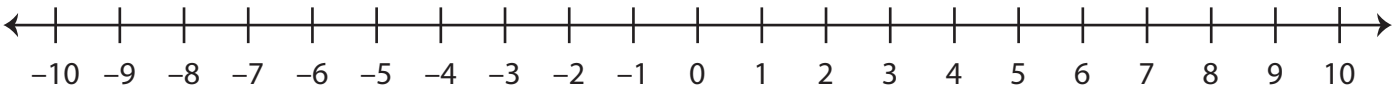

a) 6 b) –7 c) 8 d) –2

2)

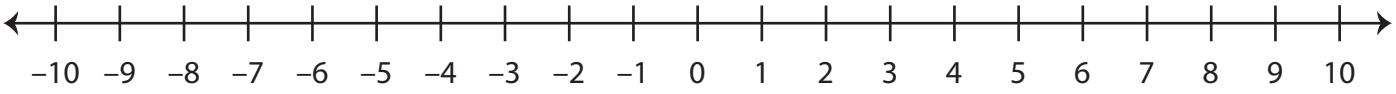

a) –10 b) 5 c) –4 d) 9

B) Observe the number line and answer the questions.

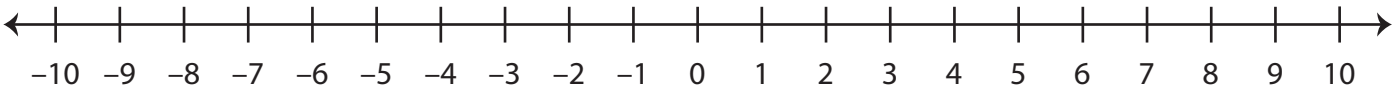

1) What integer is 6 units to the right of –3 ? _____

2) What integer is 7 units to the right of –2 ? _____

3) What integer is 4 units to the left of 1 ? _____

4) What integer is 3 units to the left of 10 ? _____

5) What integer is 5 units to the left of –5 ? _____

6) What integer is 8 units to the right of –9 ? _____

7) What integer is 2 units to the right of 7 ? _____