Writing Subtraction Sentences

Write the subtraction equation represented on each number line.

1)

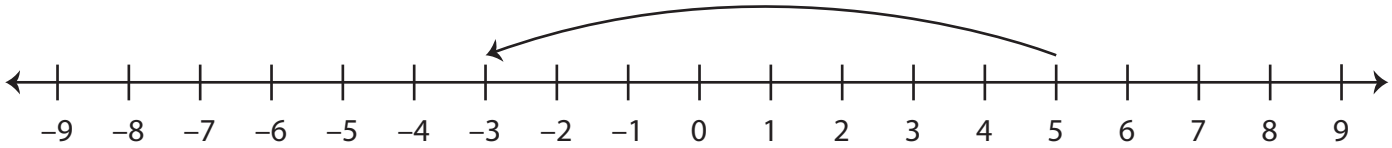

_____ – _____ = _____

2)

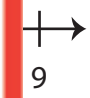

3)

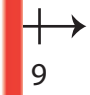

4)

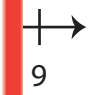

Preview

Become a member to unlock unrestricted access to both printable and online worksheets.

www.tutoringhour.com

5)

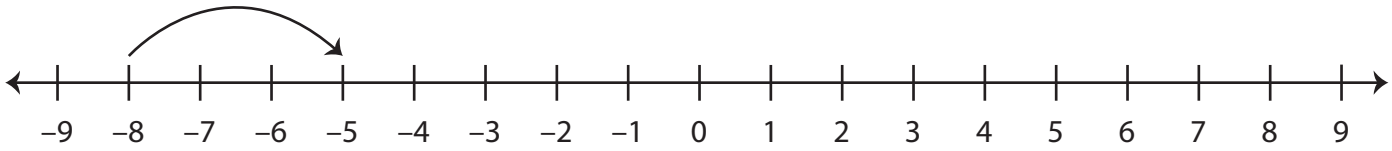

_____ – _____ = _____

6)

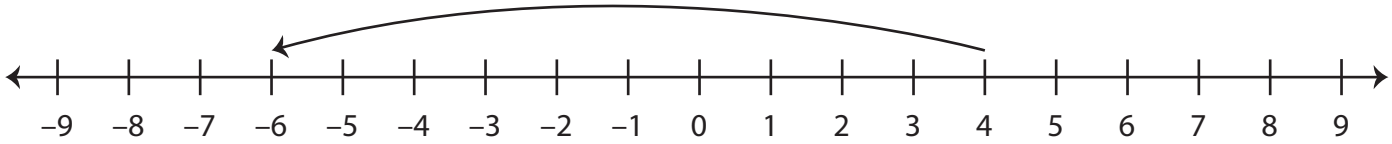

_____ – _____ = _____