Measuring Length

A) Measure the length of each line segment.

1) 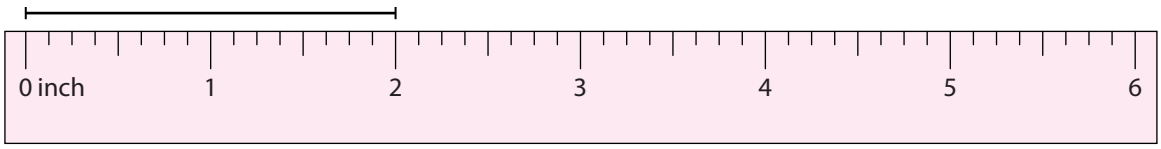

_____ inches

2) 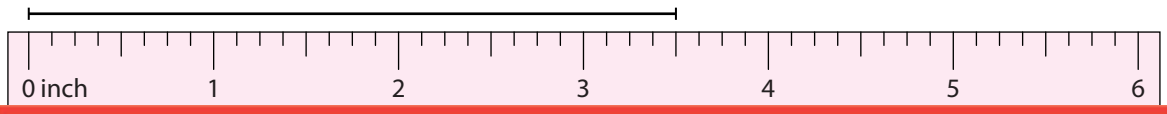

inches

3) ches

4) ches

B) I

Preview

Become a member to unlock unrestricted access to both printable and online worksheets.

www.tutoringhour.com

2) 3 inches

3) $2\frac{1}{4}$ inches

4) 5 inches