Measuring Length

A) Measure the length of each line segment.

1) 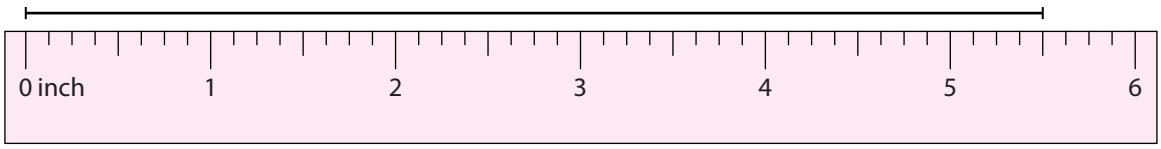

_____ inches

2) 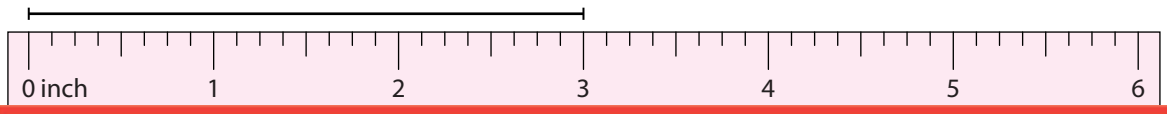

inches

3) ches

4) ches

B) I

Preview

Become a member to unlock unrestricted access to both printable and online worksheets.

www.tutoringhour.com

2) $1\frac{1}{2}$ inches

3) 4 inches

4) $3\frac{3}{4}$ inches