Points, Lines, Rays, and Line Segments

Identify each figure as a point, ray, line, or line segment.

1)

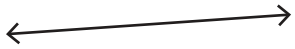

2)

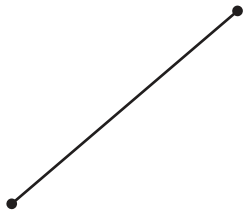

3)

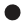

4)

Preview

Become a member to unlock unrestricted access to both printable and online worksheets.

www.tutoringhour.com

7)

8)

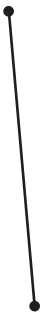

9)

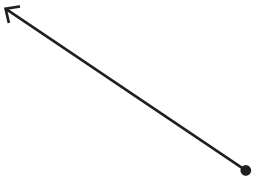