Points, Lines, Rays, and Line Segments

Identify each figure as a point, ray, line, or line segment.

1)

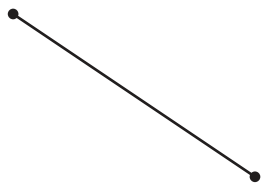

_____

2)

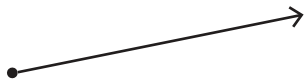

_____

3)

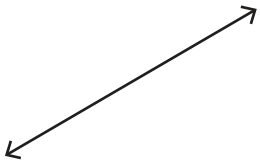

_____

4)

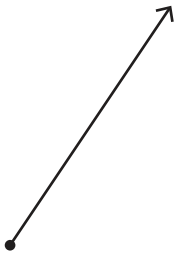

_____

5)

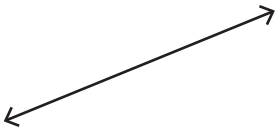

_____

6)

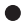

_____

7)

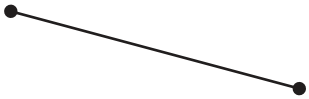

_____

8)

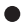

_____

9)

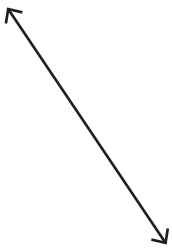

_____