Converting Liters to Milliliters

Write the capacity of each individual container.

1)	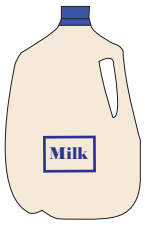 2 L = 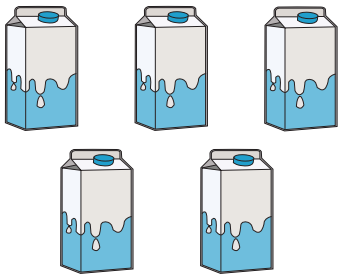	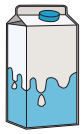 = _____ mL
2)	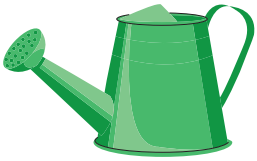 6 L = 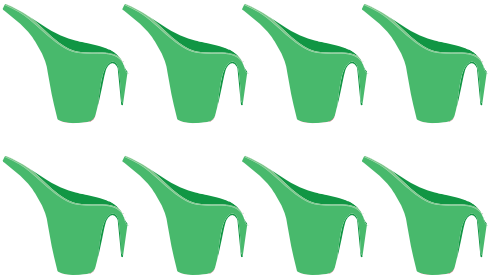	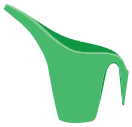 = _____ mL
3)	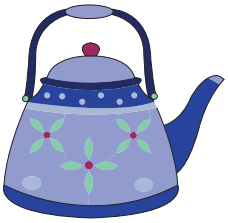 1L = 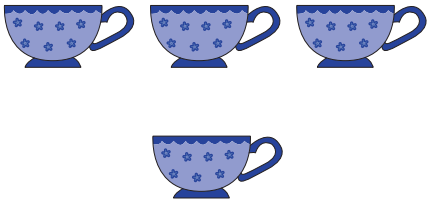	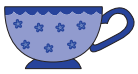 = _____ mL
4)	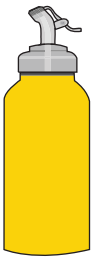 2 L = 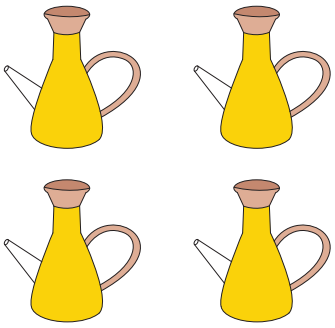	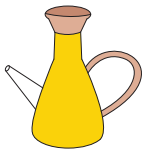 = _____ mL
5)	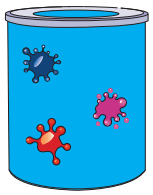 1 L = 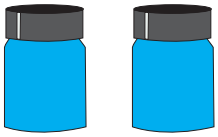	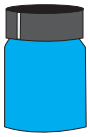 = _____ mL