Comparing Money

Compare the prices of the products in store A and store B and determine which store sells each product at a lower price and check the appropriate box.

Store A	Store B
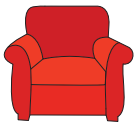 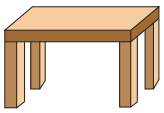 $	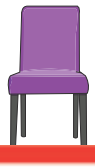 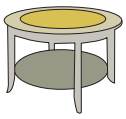 05
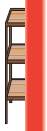 $	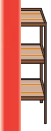 1

Preview

Become a member to unlock unrestricted access to both printable and online worksheets.

www.tutoringhour.com

1)

2)

3) 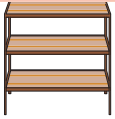 ☐ Store A ☐ Store B

4) 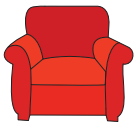 ☐ Store A ☐ Store B

5) 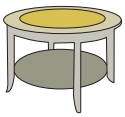 ☐ Store A ☐ Store B