Adding Money

Answer Key

Read the list, write the price of each item, and find the total amount.

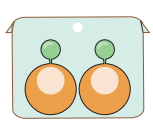
37¢

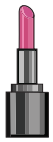
46¢

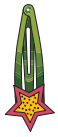
25¢

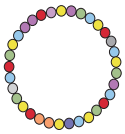
53¢

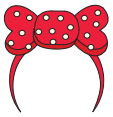
50¢

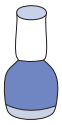
24¢

1)

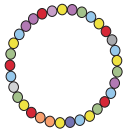	53¢
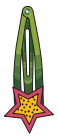	25¢
Total	78¢

2)

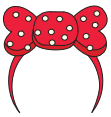	50¢
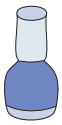	24¢
Total	74¢

3)

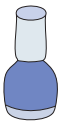	24¢
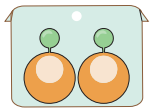	37¢
Total	61¢

4)

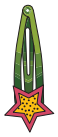	25¢
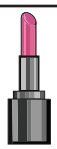	46¢
Total	71¢

5)

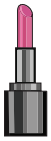	46¢
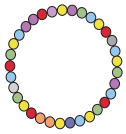	53¢
Total	99¢

6)

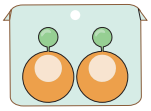	37¢
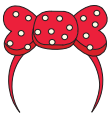	50¢
Total	87¢

7)

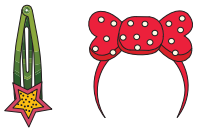

How much would you have to pay in total to buy the hair clip and the hairband?

75¢