Adding Money

Answer Key

Read the list, write the price of each item, and find the total amount.

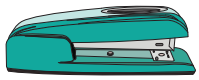
73¢

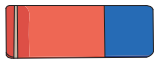
10¢

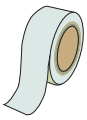
17¢

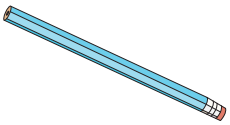
15¢

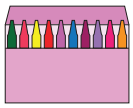
28¢

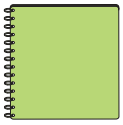
55¢

1)

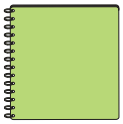	55¢
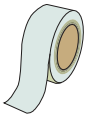	17¢
Total	72¢

2)

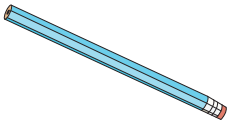	15¢
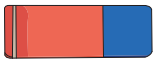	10¢
Total	25¢

3)

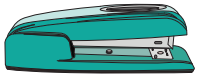	73¢
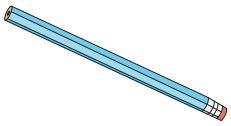	15¢
Total	88¢

4)

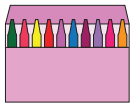	28¢
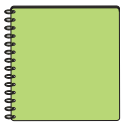	55¢
Total	83¢

5)

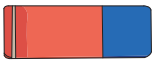	10¢
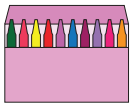	28¢
Total	38¢

6)

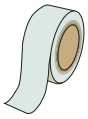	17¢
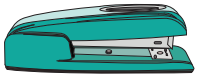	73¢
Total	90¢

7)

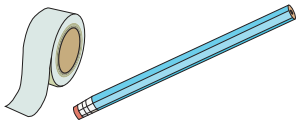

How much would you have to pay in total to buy the tape and the pencil?

32¢