Adding Money

Read the list, write the price of each item, and find the total amount.

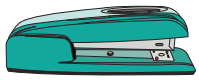
73¢

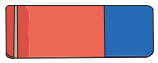
10¢

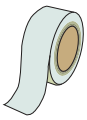
17¢

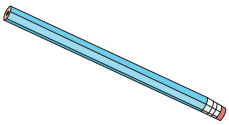
15¢

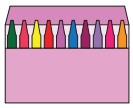
28¢

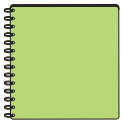
55¢

1)

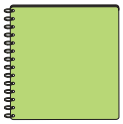	
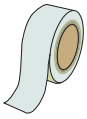	
Total	

2)

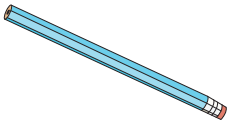	
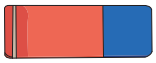	
Total	

3)

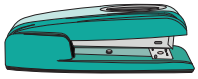	
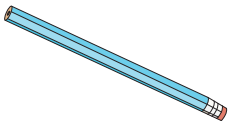	
Total	

4)

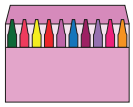	
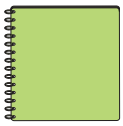	
Total	

5)

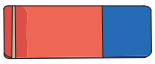	
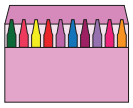	
Total	

6)

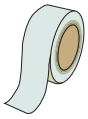	
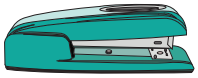	
Total	

7)

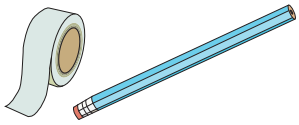

How much would you have to pay in total to buy the tape and the pencil?

_____