Adding Money

Answer Key

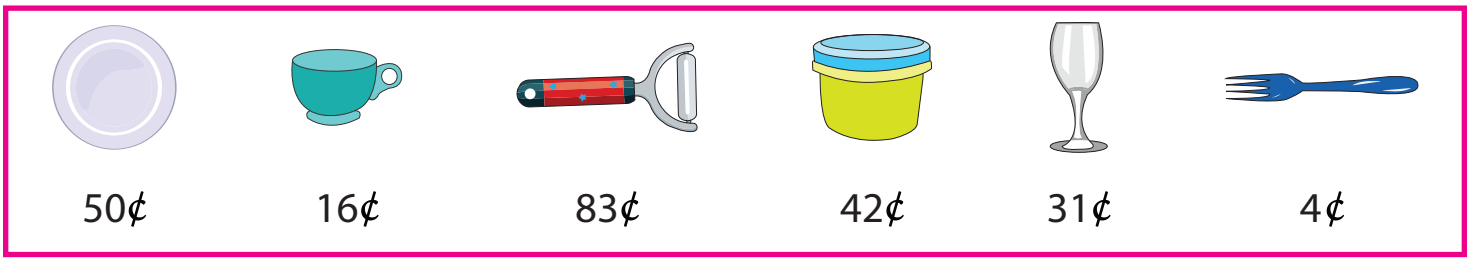

Read the list, write the price of each item, and find the total amount.

1)

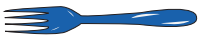	4¢
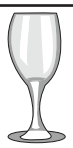	31¢
Total	35¢

2)

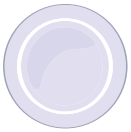	50¢
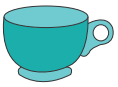	16¢
Total	66¢

3)

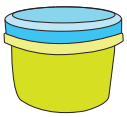	42¢
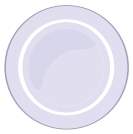	50¢
Total	92¢

4)

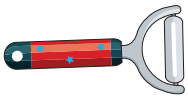	83¢
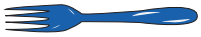	4¢
Total	87¢

5)

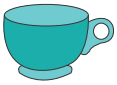	16¢
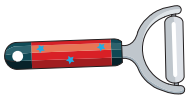	83¢
Total	99¢

6)

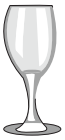	31¢
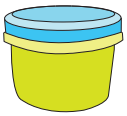	42¢
Total	73¢

7)

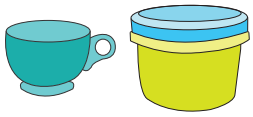

How much would you have to pay in total to buy the cup and the container?

58¢