Adding Money

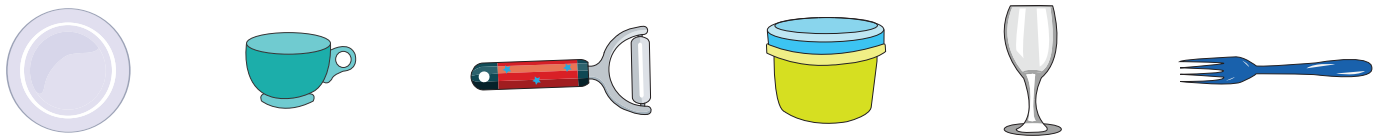

Read the list, write the price of each item, and find the total amount.

50¢	16¢	83¢	42¢	31¢	4¢

1)

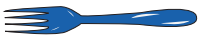	
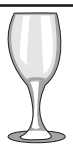	
Total	

2)

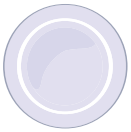	
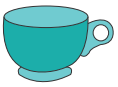	
Total	

3)

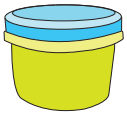	
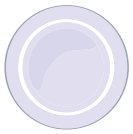	
Total	

4)

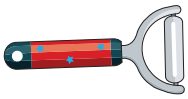	
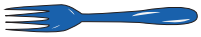	
Total	

5)

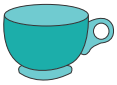	
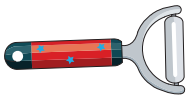	
Total	

6)

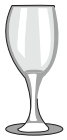	
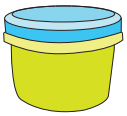	
Total	

7)

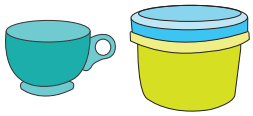

How much would you have to pay in total to buy the cup and the container?

_____