Subtracting Money

Store 1 and Store 2 offer same products at different prices. Compare the prices to determine how much Ruby has saved or lost.

Store 1	Store 2
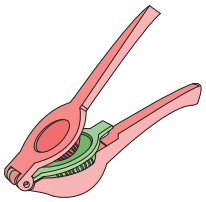 $4.35 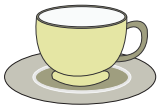 $5.67	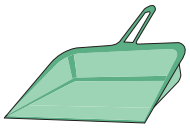 $5.59 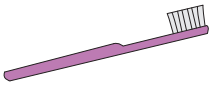 $3.45

Preview

Become a member to unlock unrestricted access to both printable and online worksheets.

www.tutoringhour.com

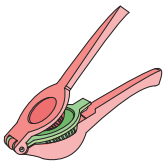	1		
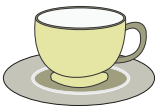	1		
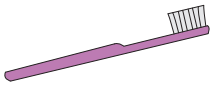	1		