Subtracting Money

Answer Key

Subtract the price of the object from the money in each wallet and write the amount left after purchase.

1) 13¢ – 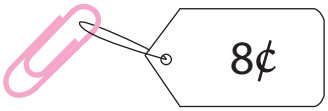 8¢ = **5¢**

2) 52¢ – 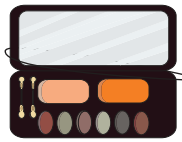 49¢ = **3¢**

3) 21¢ – 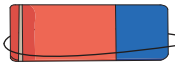 15¢ = **6¢**

4) 68¢ – 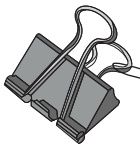 53¢ = **15¢**

5) 70¢ – 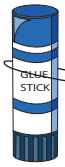 60¢ = **10¢**

6) 44¢ – 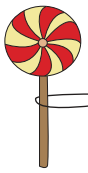 37¢ = **7¢**