Subtracting Money

Subtract the price of the object from the money in each wallet and write the amount left after purchase.

1) 13¢ – 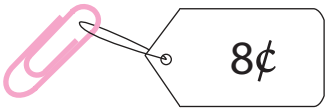

= _____

2) 52¢ – 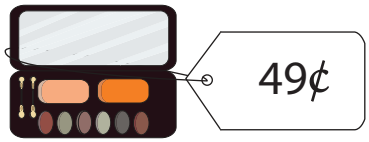

= _____

3) 21¢ – 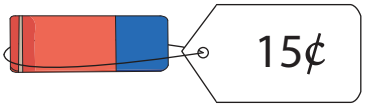

= _____

4) 68¢ – 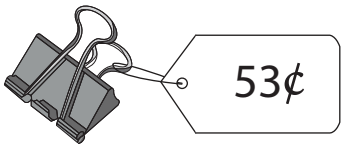

= _____

5) 70¢ – 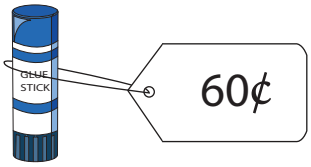

= _____

6) 44¢ – 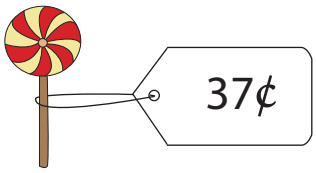

= _____