Subtracting Money

Subtract the price of the object from the money in each wallet and write the amount left after purchase.

1) 50¢ – 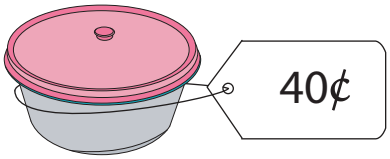

= _____

2) 65¢ – 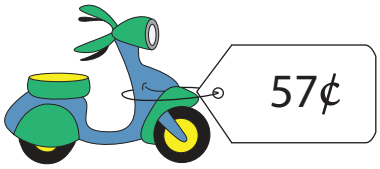

= _____

3) 42¢ – 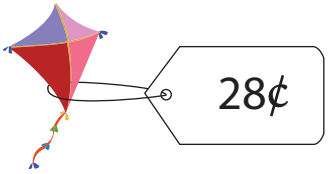

= _____

4) 99¢ – 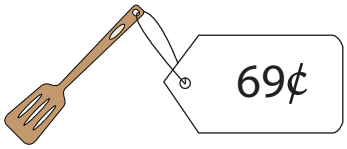

= _____

5) 80¢ – 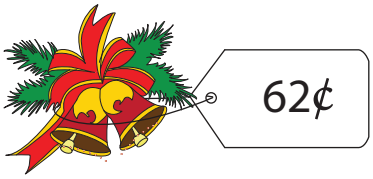

= _____

6) 54¢ – 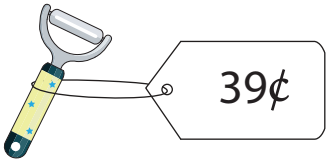

= _____