Multiplication with Arrays

Answer Key

Count the number of rows and columns in each array and complete the multiplication sentence.

1)

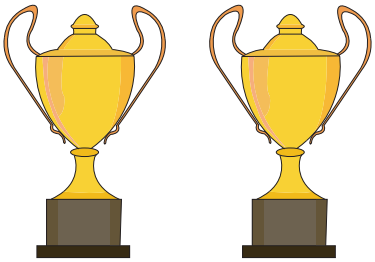

How many rows are there? **1**

How many columns are there? **2**

Multiplication Sentence:

1 × **2** = **2**

2)

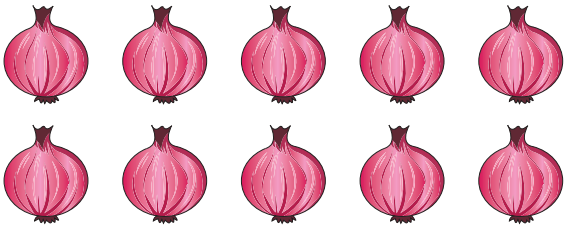

How many rows are there? **2**

How many columns are there? **5**

Multiplication Sentence:

2 × **5** = **10**

3)

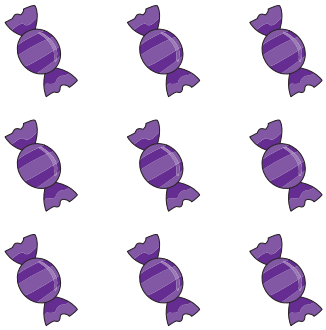

How many rows are there? **3**

How many columns are there? **3**

Multiplication Sentence:

3 × **3** = **9**

4)

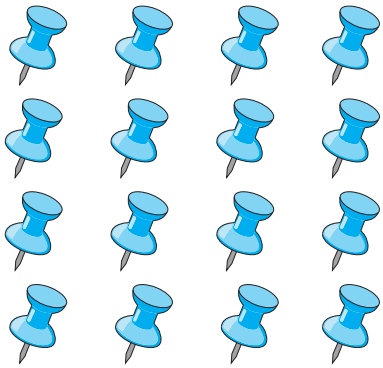

How many rows are there? **4**

How many columns are there? **4**

Multiplication Sentence:

4 × **4** = **16**