Equivalent Fractions | Number Line

1)

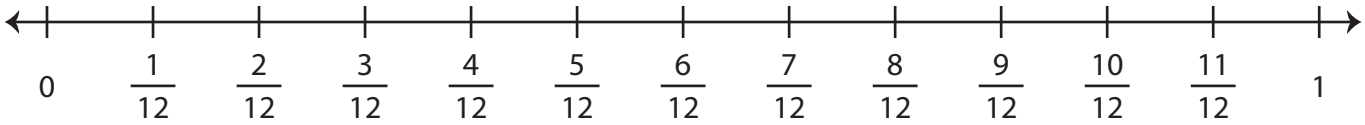

Plot the fraction equivalent to $\frac{1}{3}$ on the number line.

2) Pl

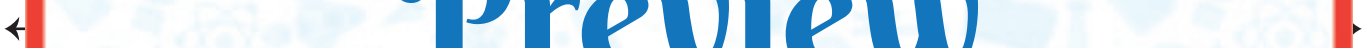

3) Pl

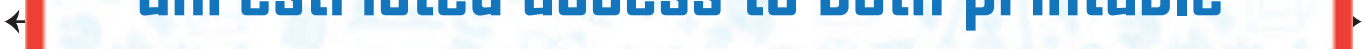

4) Pl

Preview

Become a member to unlock unrestricted access to both printable and online worksheets.

www.tutoringhour.com

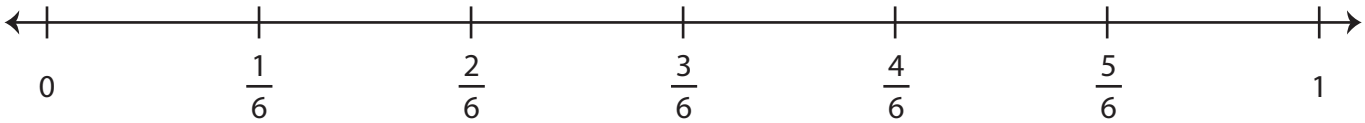

5)

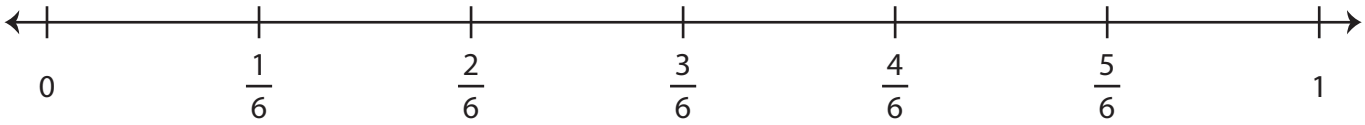

Plot the fraction equivalent to $\frac{1}{2}$ on the number line.