# Ordered Pairs

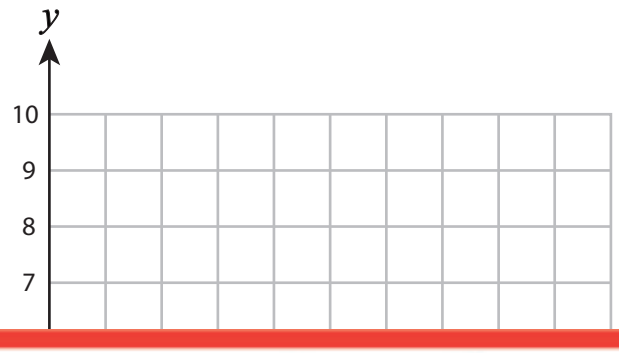

A) Plot each point on the coordinate plane.

1) M( 7, 3 )

2) D( 3, 5 )

3) T( 8, 1 )

4) A( 8, 10 )

5) V(

7) U

9) K(

Preview

Become a member to unlock unrestricted access to both printable and online worksheets.

www.tutoringhour.com

B)

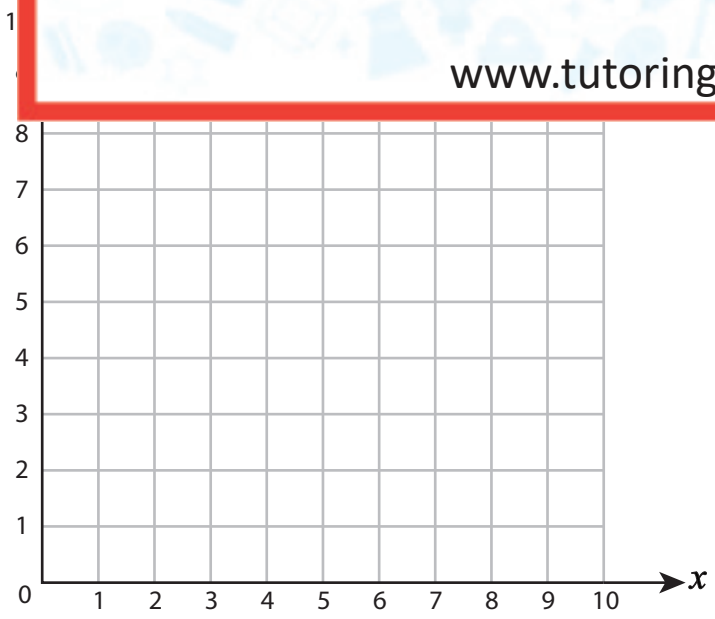


12) Draw a ☆ at ( 7, 4 ).

13) Draw a ▭ at ( 3, 8 ).

14) Draw a △ at ( 5, 0 ).

15) Draw a □ at ( 9, 6 ).