Perpendicular Lines

Draw a line perpendicular to each given line.

1)

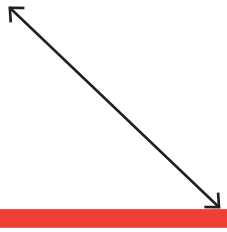

2)

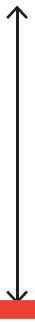

3)

Preview

Become a member to unlock unrestricted access to both printable and online worksheets.

www.tutoringhour.com

Draw

5)

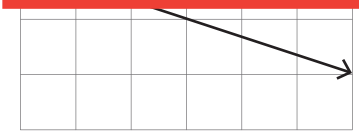

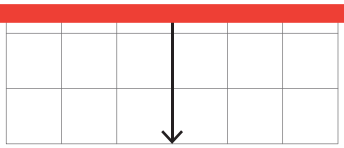

7)

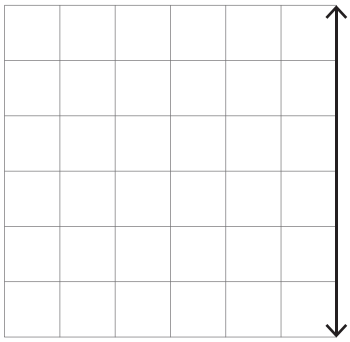

8)

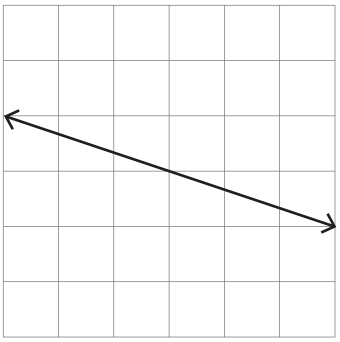