Perimeter of a Polygon

Answer Key

Find the perimeter of each regular polygon.

1)

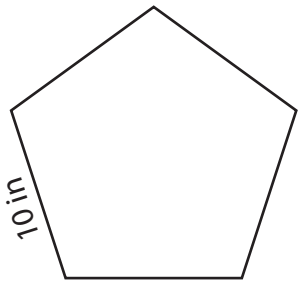

Perimeter = **50 in**

2)

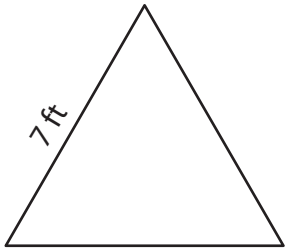

Perimeter = **21 ft**

3)

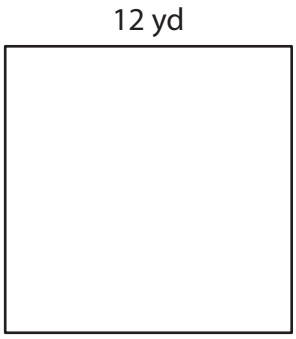

Perimeter = **48 yd**

4)

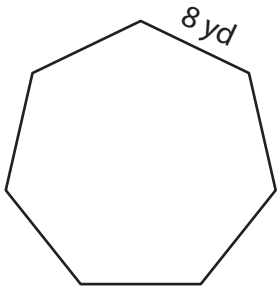

Perimeter = **56 yd**

5)

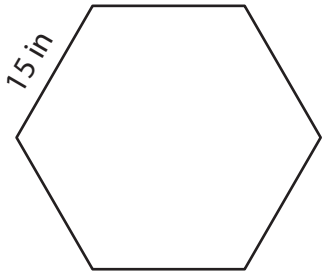

Perimeter = **90 in**

6)

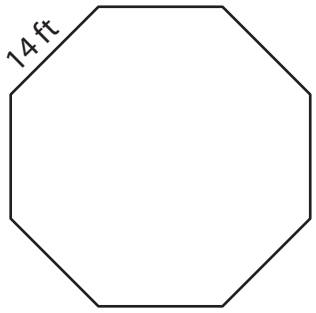

Perimeter = **112 ft**

7)

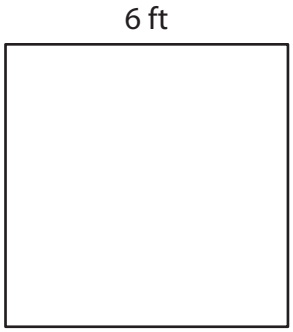

Perimeter = **24 ft**

8)

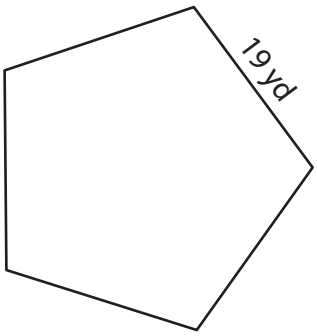

Perimeter = **95 yd**

9)

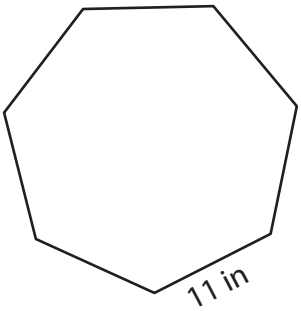

Perimeter = **77 in**