Polygons | Finding the Unknown Sides

Find the value of x, and the length of the unknown sides.

1)

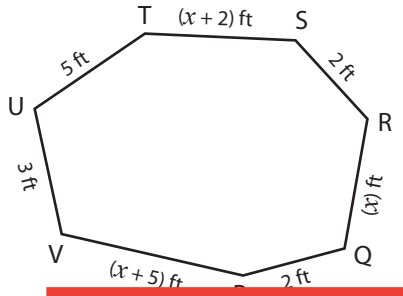

2)

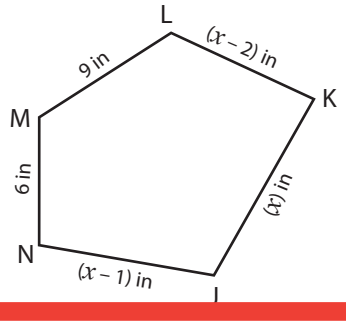

3)

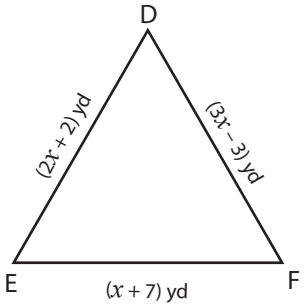

P ;

QR =

4)

X

D

6 ft

C

P ;

UV =

Preview

Become a member to unlock unrestricted access to both printable and online worksheets.

www.tutoringhour.com

7)

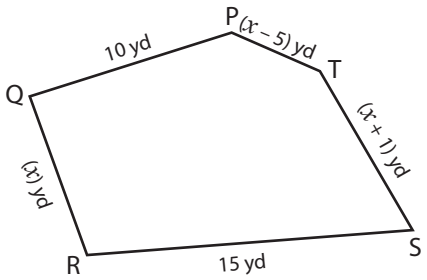

Perimeter = 39 yd; x = _____ ;

QR = _____ ; ST = _____ ; TP = _____

8)

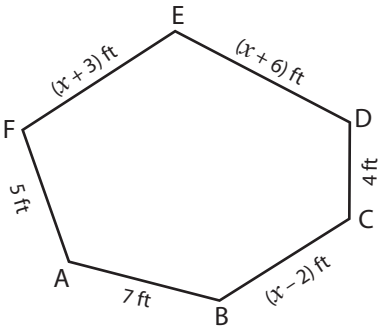

Perimeter = 53 ft; x = _____ ;

BC = _____ ; DE = _____ ; EF = _____

9)

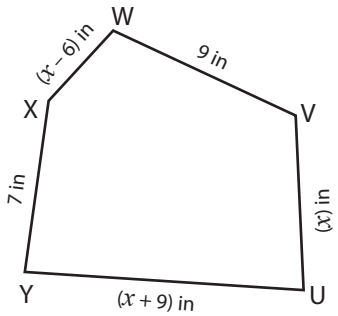

Perimeter = 40 in; x = _____ ;

UV = _____ ; WX = _____ ; UY = _____