Polygons | Finding the Unknown Sides

Find the value of x, and the length of the unknown sides.

1)

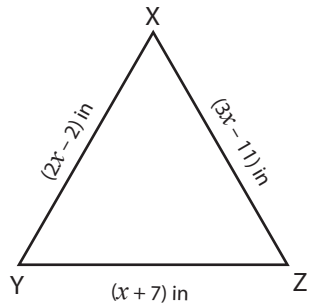

2)

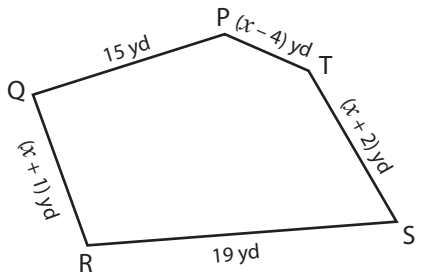

3)

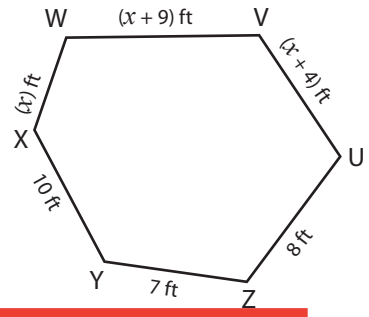

P ;

XY =

4)

V

(x – 2) in

U

P ;

CD =

Preview

Become a member to unlock unrestricted access to both printable and online worksheets.

www.tutoringhour.com

7)

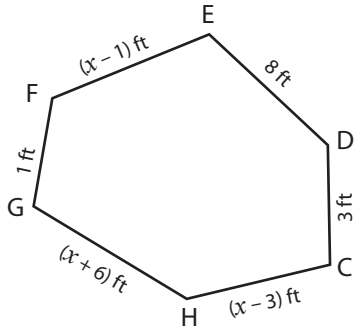

Perimeter = 44 ft; x = _____;

HC = _____; EF = _____; GH = _____

8)

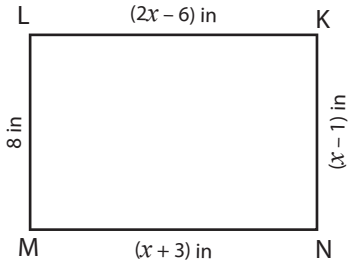

Perimeter = 40 in; x = _____;

KL = _____; MN = _____; KN = _____

9)

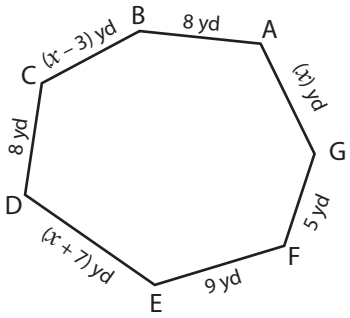

Perimeter = 58 yd; x = _____;

BC = _____; DE = _____; AG = _____