Perimeter of a Square

Answer Key

Find the perimeter of each square.

1)

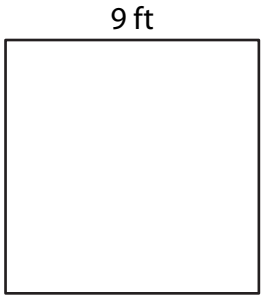

Perimeter = **36 ft**

2)

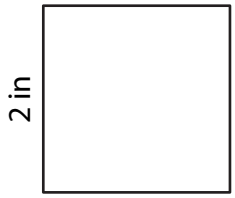

Perimeter = **8 in**

3)

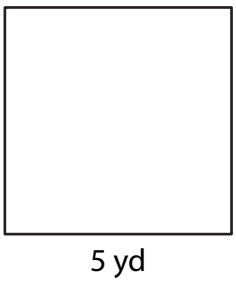

Perimeter = **20 yd**

4)

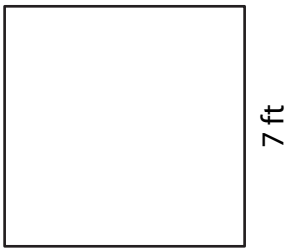

Perimeter = **28 ft**

5)

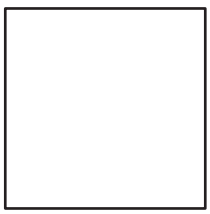

A square tablecloth has a side length of 4 feet. If Anna wants to sew a decorative border around the edge of the tablecloth, how many feet of fabric will she need?

16 feet

6)

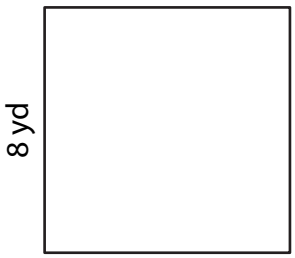

The park administration plans to install a wooden railing around a square picnic area. If each side measures 8 yards, how many yards of railing will be required?

32 yards