Pie Graph | Finding Missing Parameters

Find the missing parameter for the below pie graphs.

1)

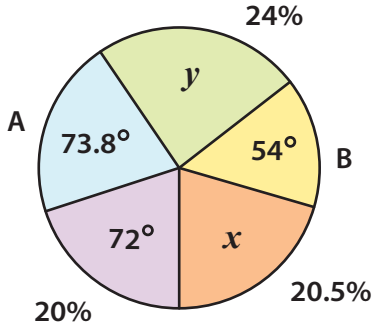

2)

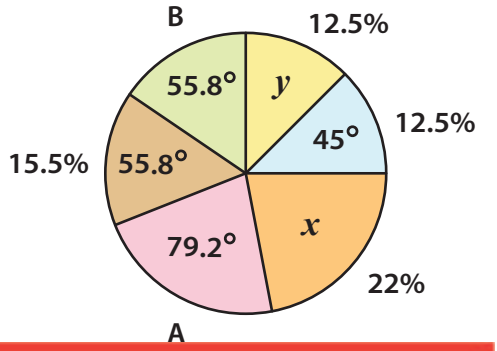

A =

x =

3)

A =

x =

Preview

Become a member to unlock unrestricted access to both printable and online worksheets.

www.tutoringhour.com

5)

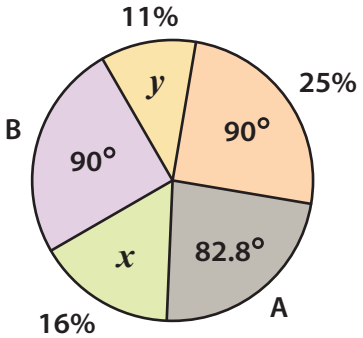

A = _____ ; B = _____

x = _____ ; y = _____

6)

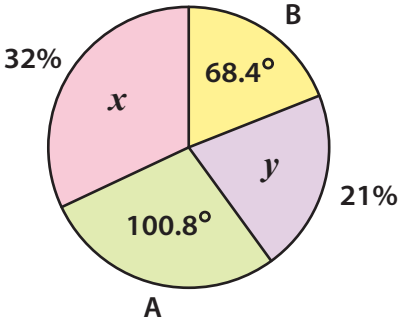

A = _____ ; B = _____

x = _____ ; y = _____