Abacus

Write the number shown on each abacus.

1) 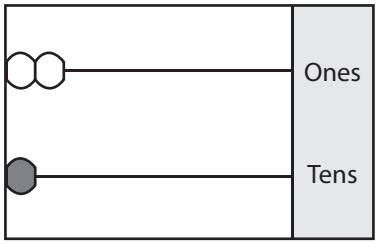

2) 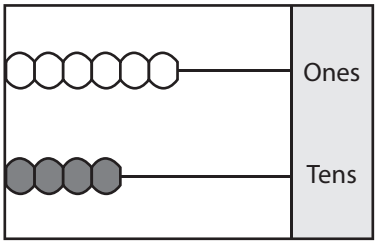

3) 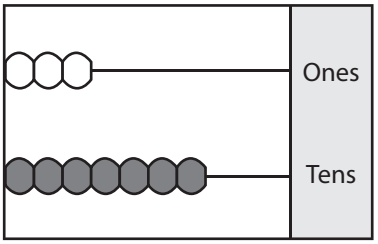

4) 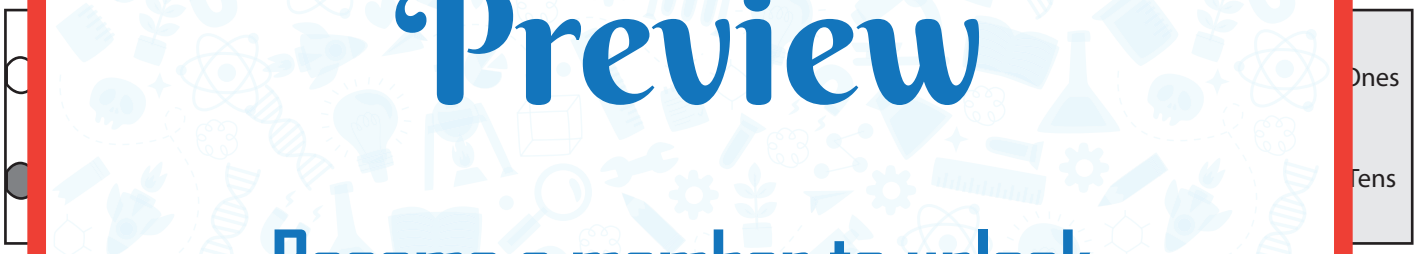

Preview

Become a member to unlock unrestricted access to both printable and online worksheets.

www.tutoringhour.com

7) 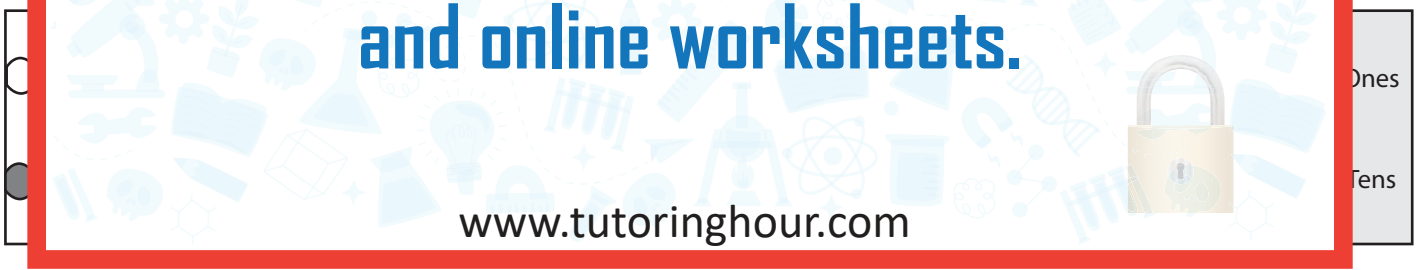

_____ _____ _____

10) 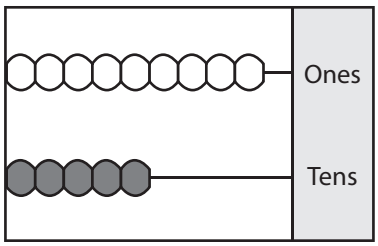

11) 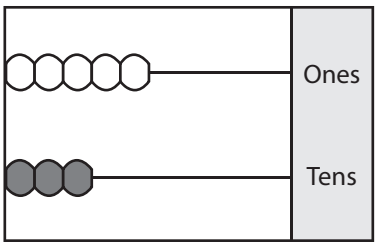

12) 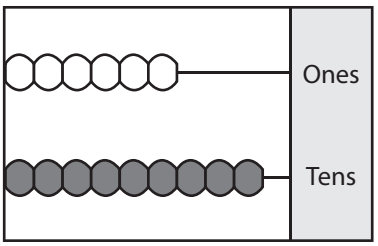

_____ _____ _____