Constant of Proportionality

Draw a graph to show the proportional relationship $y = kx$.

1) k = 9

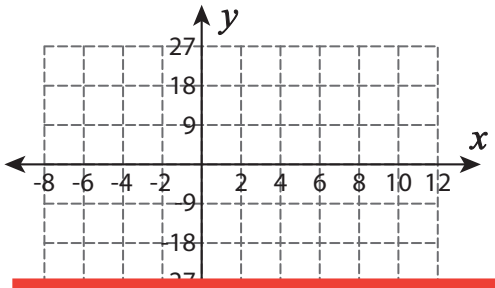

2) k = 6

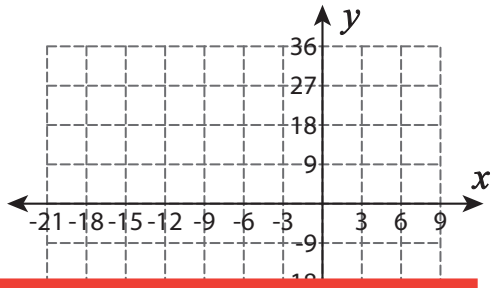

Preview

Become a member to unlock unrestricted access to both printable and online worksheets.

www.tutoringhour.com

3)

5) k = 7

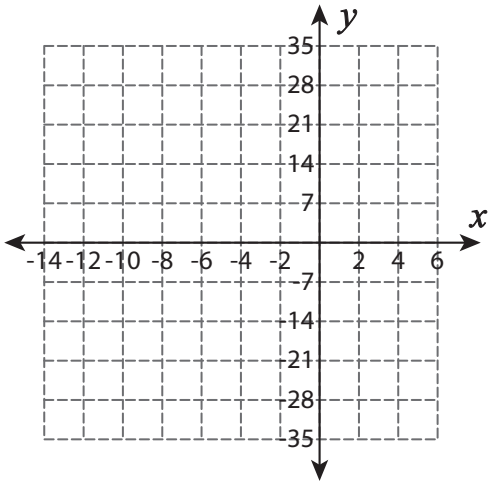

6)

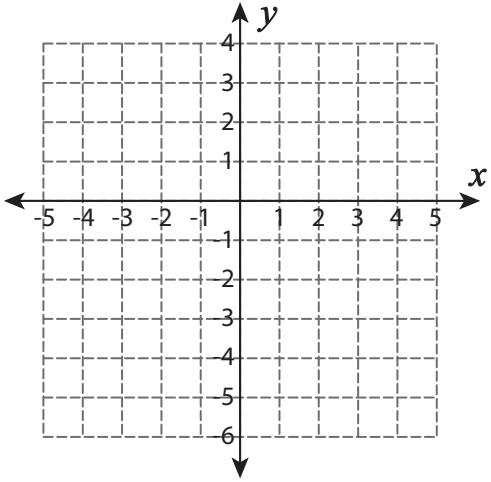

k = $\frac{1}{2}$