Constant of Proportionality

Identify the constant of proportionality (k) and write the proportional relationship ($y = kx$).

1)

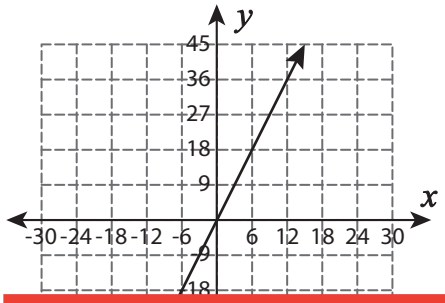

2)

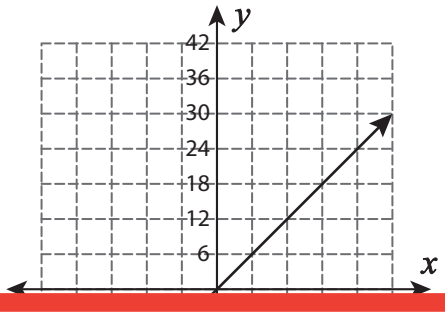

3)

Preview

Become a member to unlock unrestricted access to both printable and online worksheets.

www.tutoringhour.com

5)

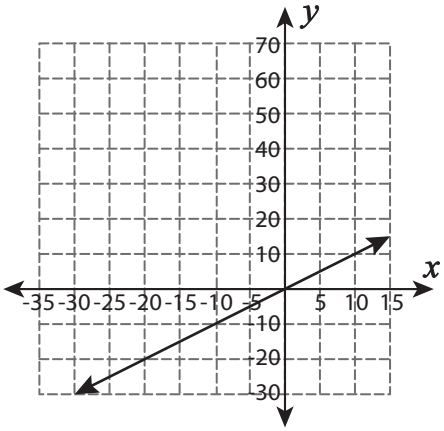

6)

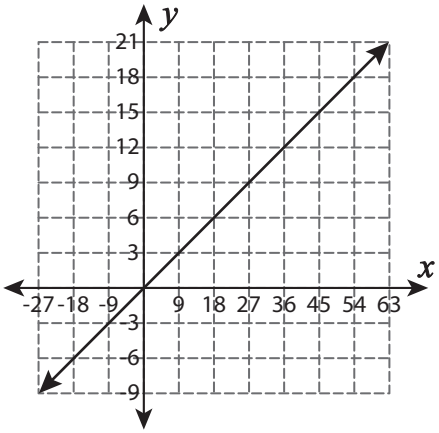