Rounding Money

Answer Key

A) Round the price of each item to the nearest dollar.

1) 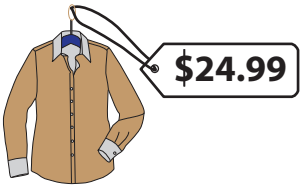

$25

2) 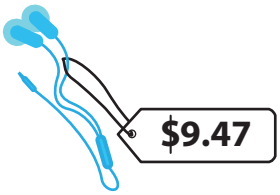

$9

3) 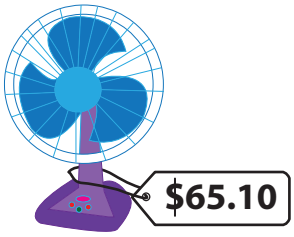

$65

B) Round the price of each item to the nearest ten dollars.

1) 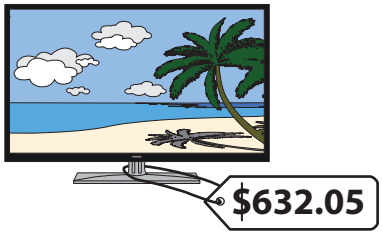

$630

2) 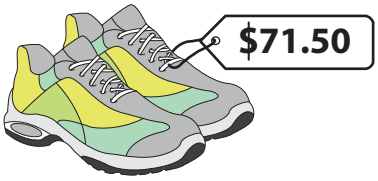

$70

3) 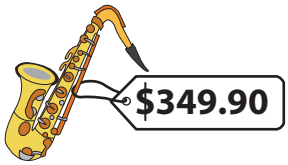

$350

C) Round each amount to the nearest dollar.

1) $18.20 $18

2) $3.76 $4

3) $6.99 $7

4) $97.05 $97

5) $52.34 $52

6) $8.63 $9

D) Round each amount to the nearest ten dollars.

1) $817.53 $820

2) $34.70 $30

3) $43.09 $40

4) $746.81 $750

5) $995.16 $1,000

6) $22.98 $20