Rounding to the Nearest Hundred

A) Round each number to the nearest hundred.

1) 289

i)

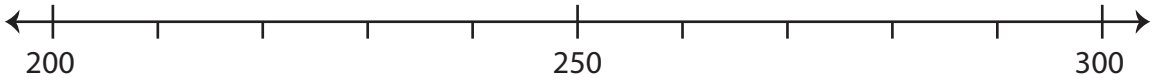

Graph 289 on the number line.

ii) Which number is closer to 289 on the number line? a) 200 b) 300

iii) What is 289 rounded to the nearest hundred? _____

2) 1,542

i)

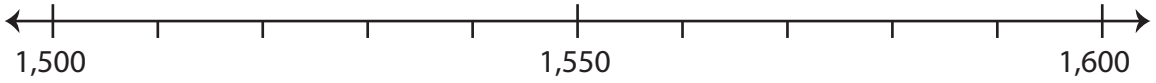

Graph 1,542 on the number line.

ii) Which number is closer to 1,542 on the number line? a) 1,500 b) 1,600

iii) What is 1,542 rounded to the nearest hundred? _____

B) Round each number to the nearest hundred.

1) 402 _____

2) 6,126 _____

3) 8,675 _____

4) 170 _____

5) 506 _____

6) 9,963 _____

7) 7,752 _____

8) 274 _____

9) 989 _____

10) 3,591 _____