Sorting and Categorizing

Answer Key

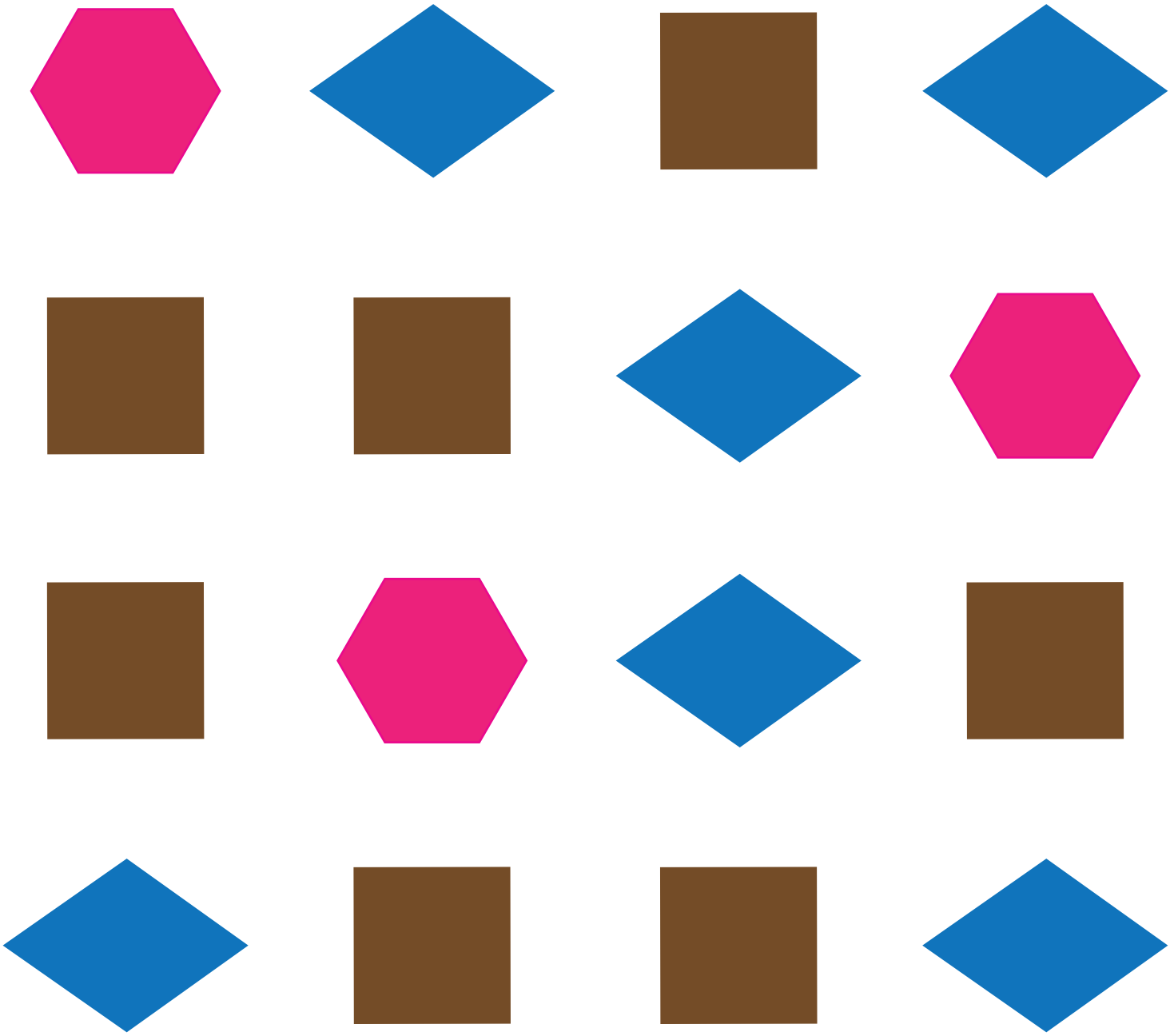

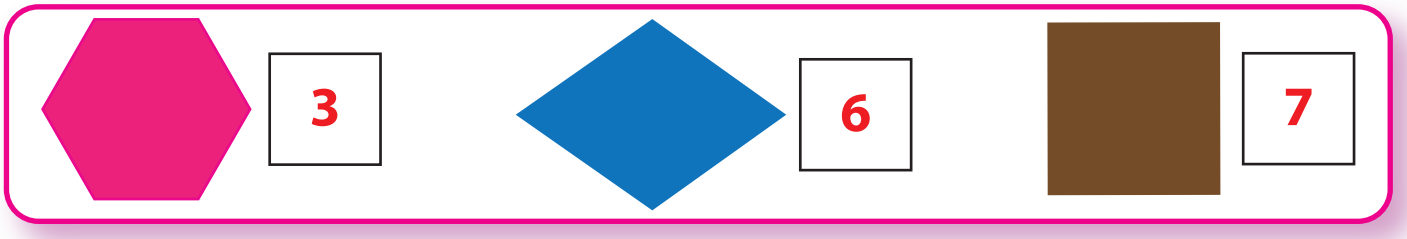

Sort and write how many shapes of each type there are.