Sorting and Categorizing

Answer Key

Sort and write how many shapes of each type there are.

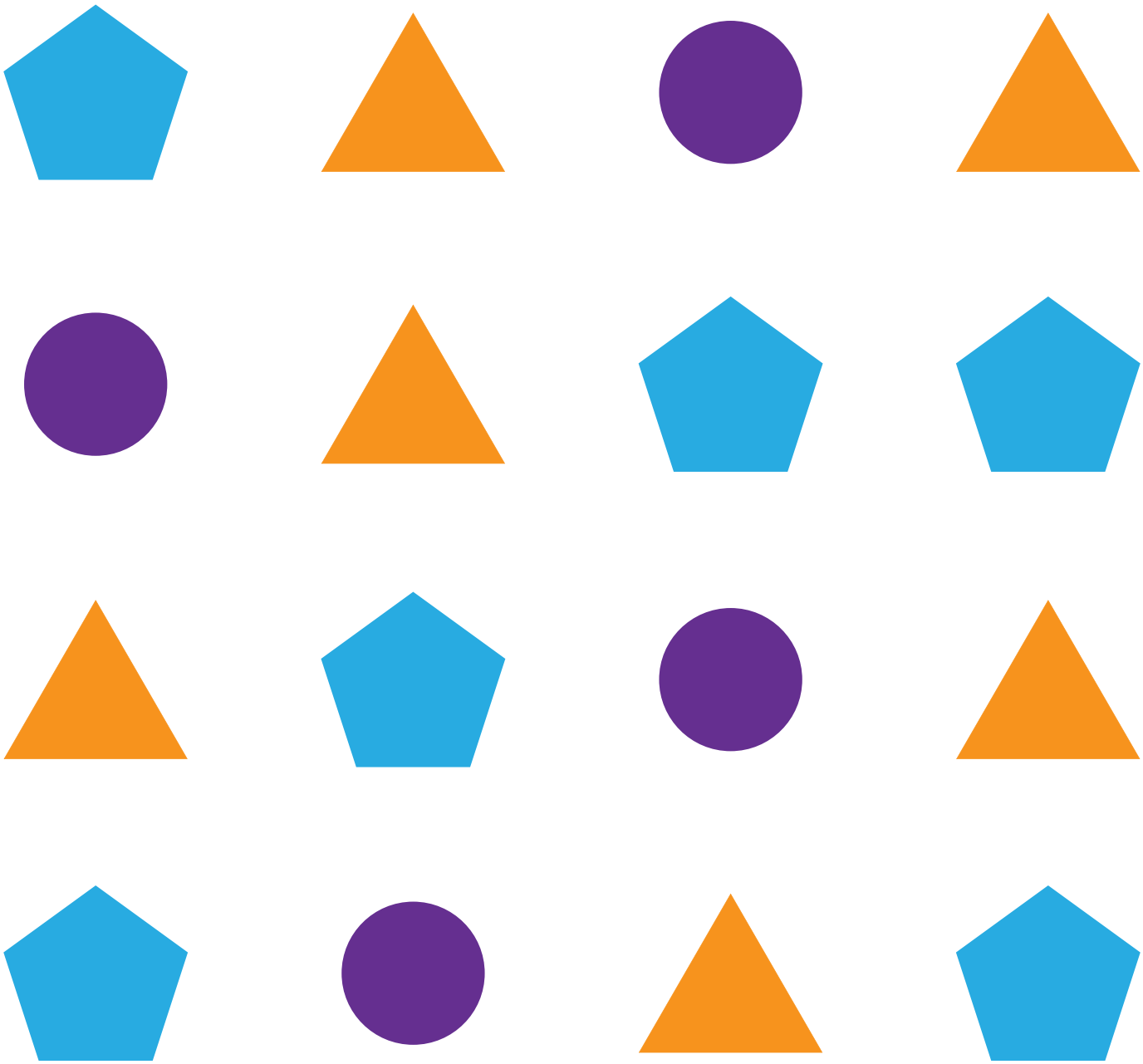

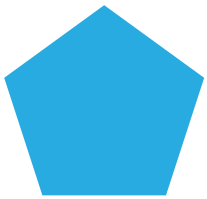

6

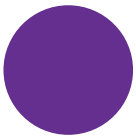

4

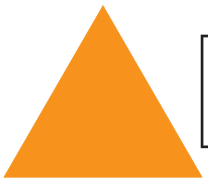

6