Subtraction within 20

Count the pictures in each set and write the difference.

1) 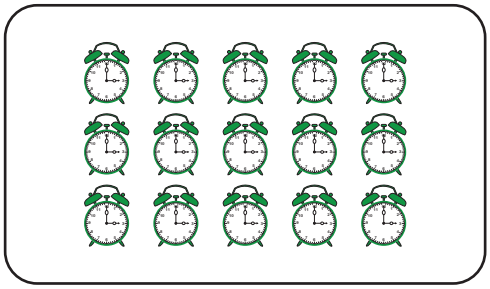 – 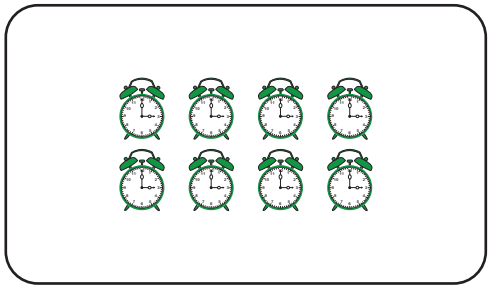 = _____

2)

3)

4) 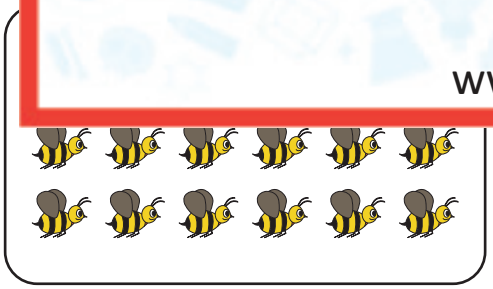 – 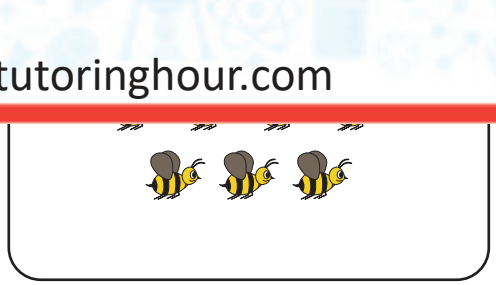 = _____

5) 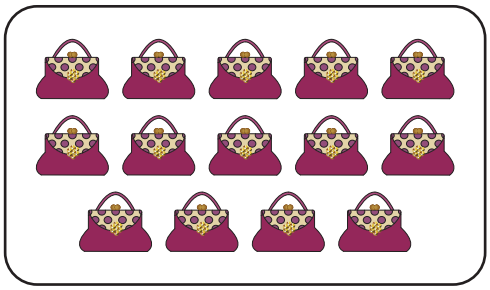 – 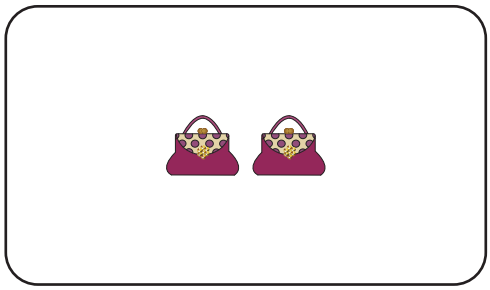 = _____

Preview

Become a member to unlock unrestricted access to both printable and online worksheets.

www.tutoringhour.com