Symmetry

Answer Key

Is the dotted line on each shape a line of symmetry or not?

1)

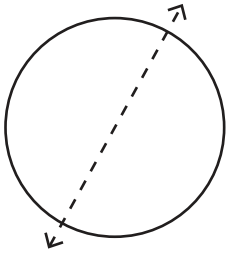

- [x] It is a line of symmetry.
- [ ] It is not a line of symmetry.

2)

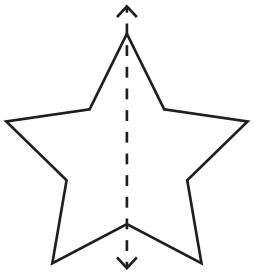

- [x] It is a line of symmetry.
- [ ] It is not a line of symmetry.

3)

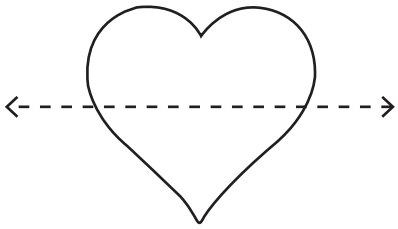

- [ ] It is a line of symmetry.
- [x] It is not a line of symmetry.

4)

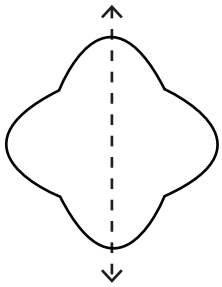

- [x] It is a line of symmetry.
- [ ] It is not a line of symmetry.

5)

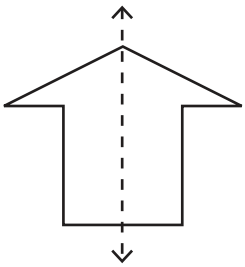

- [x] It is a line of symmetry.
- [ ] It is not a line of symmetry.

6)

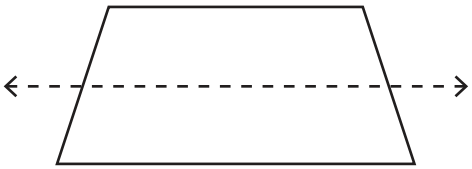

- [ ] It is a line of symmetry.
- [x] It is not a line of symmetry.

7)

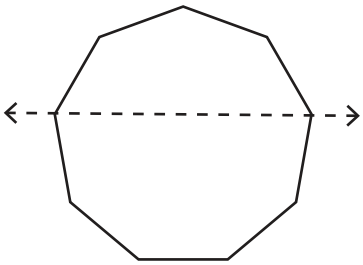

- [ ] It is a line of symmetry.
- [x] It is not a line of symmetry.

8)

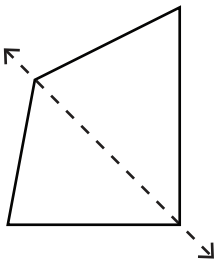

- [ ] It is a line of symmetry.
- [x] It is not a line of symmetry.